MATHEMATICAL ACTIVITIES - PP1 TERM 3 2023

1.

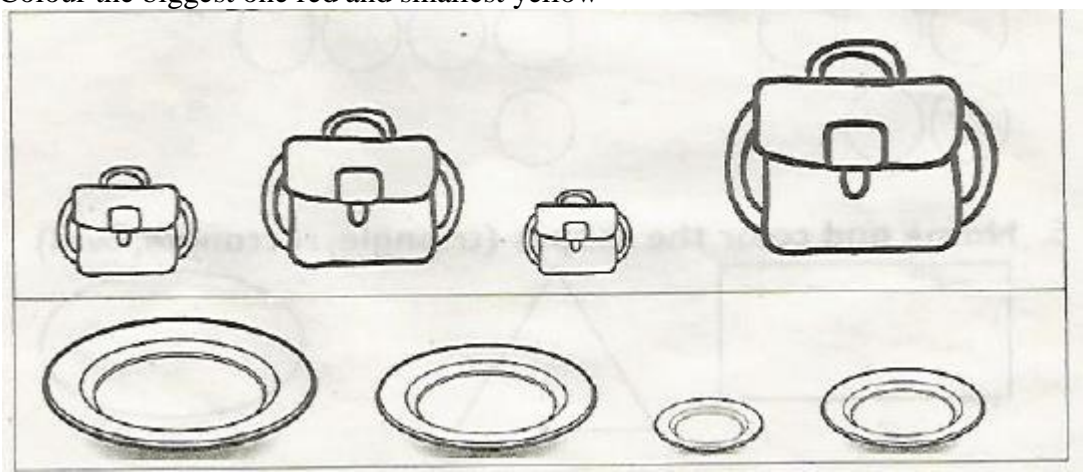

Colour the biggest one red and smallest yellow

2.

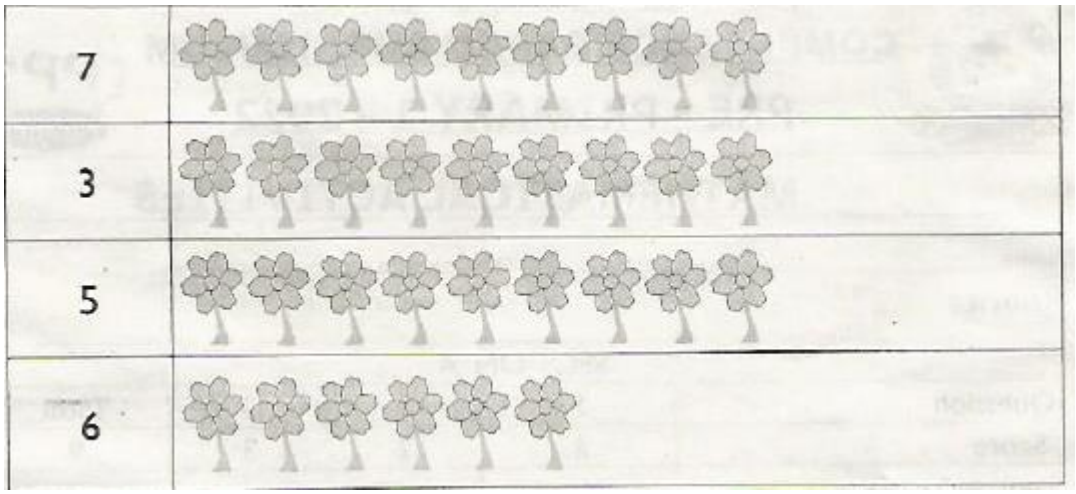

Circle the correct number value

3. Write the missing numbers

7		9				12

SECTION B

4. Add

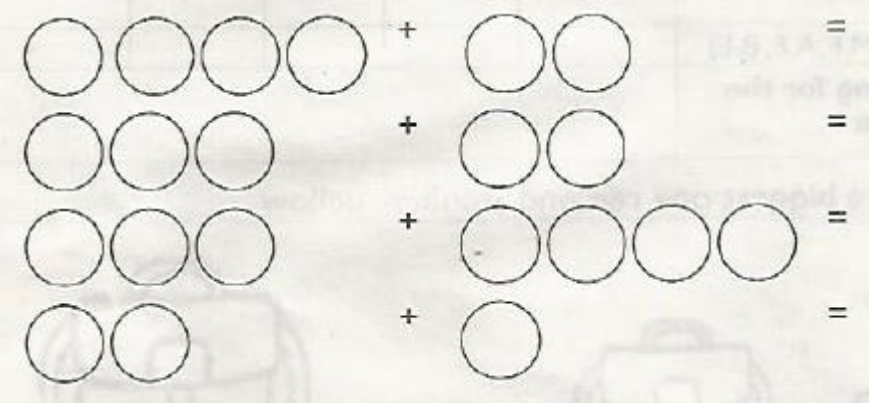

5.

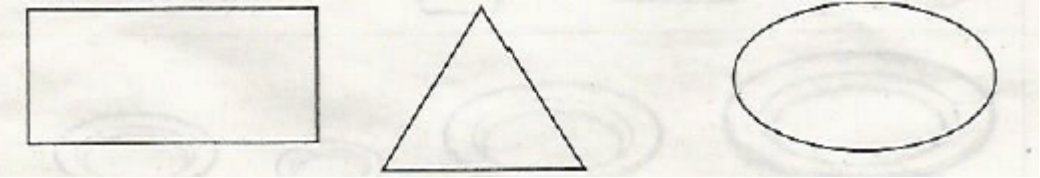

Name and color the shapes (triangle, rectangle, oval)

MARKING SCHEME

2. 6
3.

7	8	9	10	11	12

4. 6
   5
   7
   3
5. Rectangle
   Triangle
   Oval