NAME:……..……CLASS:……ADM NO:……..
MATHEMATICS
FORM 1 (MARKING SCHEME)
TERM 2
END TERM EXAM

<u>INSTRUCTIONS</u>:
Write your name and admission number in the spaces provided.
All workings and answers must be clearly written in the spaces provided.

1. Write in words 437 308 041. (2mks)
   Four hundred and thirty seven million three hundred and eight thousand and fourty one.
2. Test whether the number 24831 is divisible by 3. (3mks)
   24831
   2+4+8+3+1= $^{18}/_{3}$ = 6 it is divisible by 3
3. Three tanks are capable of holding 361, 841 and 901 of milk. Determine the capacity of the greatest vessel which can be used to fill each one of them on exact number of times. (3mks)

2	**36**	**84**	**90**
3	**18**	**42**	**45**
	6	**14**	**15**

   GCD = 2 X 3 = 6 litres
4. Write the following in standard form. (2mks)
   a. 0.001576
      1.576×10^{-3}
   b. 325.87
      3.2587×10^{2}
5. Use tables to find the:
   a. Square of 36.21 (2mks)
      $36.21^2 = (3.621 \times 10^1)^2$
      $3.621^2 \times 10^2$
      $13.111 \times 10^2 = 1311.1$
   b. Square root of 0.0293 (2mks)
      $0.0293^{½} = (2.93 \times 10^{-2})^{½}$
      $2.93^{½} \times 10^{-1}$
      1.7117×10^{-1}
      0.17117

6.

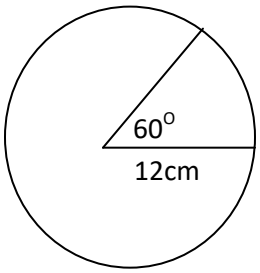

Find the perimeter of the figure below. (3mks)

$^{300}/_{360}$ x 2 x $^{22}/_{7}$ x 12 = 62.8571

Perimeter = 62.8571 + 12 + 12 = 86.8571 cm

7. If x = -2, y =-6 and z=4, find the value of: (2mks)

$$\frac{3YZ}{X}$$

$$\frac{3YZ}{X} = \frac{3X - 6 \text{ X } 4}{-2} = \frac{-72}{-2} = 36$$

8. Express the following numbers as a product of prime factors.
   a.

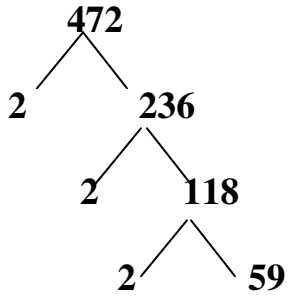

472 (2mks)

472 = 2^3 X 59

   b.

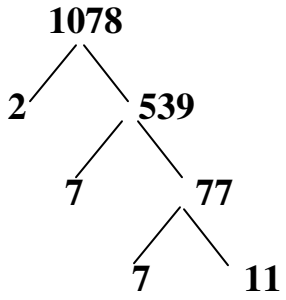

1078 (2mks)

1078= 2 X 7^2 x 11

9. Arrange the following fractions in ascending order. (2mks)

$^{11}/_{12}$, $^{5}/_{6}$, $^{2}/_{3}$, $^{5}/_{6}$

$^{11}/_{12}$ x 2, $^{5}/_{6}$ x12, $^{2}/_{3}$ x 12, $^{5}/_{6}$ x 12
11, 10, 8,10
Ascending order: $^{2}/_{3}$,$^{5}/_{6}$,$^{5}/_{6}$,$^{11}/_{12}$

10. The sum of three consecutive whole numbers is 84. Find the numbers. (3mks)

x + x + 1 + x + 2 = 84
3x + 3 = 84
$^{3x}/_{3}$ = $^{81}/_{3}$
X= 27, the numbers are : 27, 28 and 29

11. Express the following as a fraction.
    a. 0.67˙ (3mks)
    Let r = 0.6777
    10r = 6.777
    100r = 67.777
    100r – 10r = 67.777 – 6.777
    90r = $^{61}/_{90}$
    90r
    r = $^{61}/_{90}$
    b. 2.8˙3˙ (3mks)
    Let r = 2.838383
    10r = 28.383838
    100r = 283.838383
    100r – r = 283.838383 – 2.838383
    $^{99}/_{99}$r = $^{281}/_{99}$
    R= $^{281}/_{99}$ or 2 $^{83}/_{99}$

12. Maureen spent sh. 207 to buy 7 exercise books and 4 pens while Sharon spent sh. 165 to buy 5 exercise books and 5 pens of same type. Find the cost of each item. (3mks)

7e + 4p = 207 …. X 5
5e + 5p = 165 …. X 4
35e + 20p = 1035
20e + 20p = 660
$^{15}/_{15}$e $^{375}/_{15}$
e = 25
7 (25) + 4p = 207
175 + 4p = 207
$^{4}/_{4}$p = $^{32}/_{4}$

P = 8

The cost of 1 exercise book = shs. 25 and the cost of a pen sh. 8.

13. The sum of interior angles of a regular polygon is 720°. Find the number of sides of the polygon and give its name. (3mks)

$$\frac{(22n - 4)\ 90}{90} = {}^{720}/_{90}$$

2n – 4 = 8

$^{2}/_{2}n = {}^{12}/_{2}$

n = 6

number of sides = 6. hexagon

14. A lady bought US £ 5000. From this, she spent US£ 1000 on a return ticket and US£ 1750 while in USA. Upon her return, she sold the remaining dollars. Using the following exchange rate:

Currency	buying	selling
1US Dollar (£)	78.4133	78.4744

a. How much did she pay to the bank in Kenya shillings to yet the US £ 5000? (2mks)

1 US dollar = sh. 78.4744

$$\textbf{5000 dollar} = \frac{5000 \times 78.4744}{1}$$

= sh. 392 372

b. How much in Kenya shilling did she get after selling the remaining amount to the bank? (2mks)

5000 – 1000 – 1750 = 2250 dollars

1 US dollar = sh. 78.4133

$$\textbf{2250 dollars} = \frac{2250 \times 78.4133}{1}$$

= sh. 176 429.90

15. Solve the following pair of simultaneous equations graphically. (6mks)

2x – y = 3

2x – y = 3

x	**0**	**3**
y	**-3**	**3**

X + 2y = 14

x + 2y = 14

x	**0**	**4**
y	**7**	**5**

SECTION II (20MKS)

Answer all questions.

16. The travel timetable below shows the departure and arrival times for a bus flying between two towns M and R, 300km apart.

Town	**Arrival**	**Departure**
M		0830h
N	1000h	1020h
P	1310h	1340h
Q	1510h	1520h
R	1600h	

a. How long does the bus take to travel from town M to N? (2mks)

1000 _

0830

130 = 1hr 30mins

b. What time does it take at town P? (2mks)

1340

1310

30 = 30 mins

c. At what time does it arrive at town R in 12hr clock system? (2mks)

1600
1200
400 **= 4.00 pm**

d. What is its average speed for the whole journey? (4mks)

1600
0830
7 30 **= 7 ½ hrs or $^{15}/_{2}$ hrs**

Average speed = $\frac{\text{total distance covered}}{\text{Total time taken}}$

= $^{300}/^{15/}_{2}$

= 40km/h

17. Daniela spent ¼ of her net January salary on school fees. She spent ¼ of the remainder on electricity and water bills. She then spent $^{1}/_{9}$ of what was left on transport. If she finally had sh. 3400.

a. What fraction of her January salary was spent on electricity and water bill? (2mks)

¼ x ¾ = $^{3}/_{16}$

b. What fraction remained after she spent on fees, electricity and water bills? (2mks)

¼ + $^{3}/_{16}$ = $^{7}/_{16}$

Remaining = $^{16}/_{16}$ – $^{7}/_{16}$ = $^{9}/_{16}$

c. What fraction was spent on transport? (2mks)

$^{1}/_{9}$ x $^{9}/_{16}$ = $^{1}/_{16}$

d. Calculate her net January salary. (4mks)

$^{7}/_{16}$ + $^{1}/_{16}$ = ½

½ ⟶ 3400

1 ⟶ $\frac{1 \times 3400}{½}$

= sh. 6800