KIRINYANGA EXRA COUNTY SCHOOLS JOINT
BUSINESS STUDIES PAPER ONE 565/1

Answer All Questions In The Spaces Provided

1. State the level of production that each of the following activities belong (4mks)

Activity	Production level
(a) Harvesting sand (b) Marking exams (c) Welding work (d) Oil Retailing	

2. Outline **four** government activities aimed at attracting foreign investment (4mks)
3. State **four** circumstances under which a firm may be located near a raw material source (4mks)
4. Highlight **four** measures which government may use to control demand pull inflation (4mks)
5. For each of the following transactions. State the account to be debited and the account to be credited (4mks)

Transaction	A/c to be debited	A/c to be credited
(i)Cash deposited in business Bank account		
(ii) Owner withdrew cash for personal use		
(iii) Purchase of goods on credit		
(iv) Purchase of furniture by cheque		

6. Outline **four** drawbacks that accrue to a society that practice subsistence production (4mks)
7. Differentiate between a partnership and a co-operative society (4mks)
8.

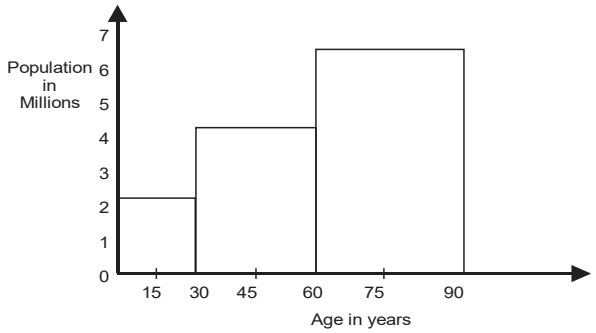

The diagram below shows a population pyramid for a certain country

Give **four** challenges facing this country (4mks)

9 The following relates to Joy Traders for the year ended 31st December 2008

Cost of goods sold	Shs. 225,000
Mark –up	25%
Drawings	Shs 25,000
Expenses	Shs 13,000
Capital as at 31st December 2008	Shs. 520,000
Additional Investment	Shs. 80,000

Determine Capital as at 1st January 2008 **(4mks)**

10. Give **four** benefits that are likely to result from the new standard Gauge Railway line in Kenya **(4mks)**
11. Highlight **four** characteristics that are unique to basic human wants **(4mks)**
12. List **four** characteristics of money **(4mks)**
13. Outline **four** reasons for maintaining a trial balance **(4mks)**
14. State **four** measures that a trader should take to ensure smooth functioning of his private warehouse **(4mks)**
15. The following balances of assets and liabilities were provided by Tana Traders as on 31st December 2008

Bank overdraft	80,000
Land	200,000
Accrued Electricity	50,000
Stock	10,000
Debtors	20,000

The business had drawings amounting to shs. 20,000 during the year. Prepare a balance sheet to determine the networth of the business at the start of the trading year **(4mks)**

16. Outline **four** benefits of sharing office machines **(4mks)**
17. Using a diagram , Illustrate how a decrease in supply occurs due to change in price
18. Give **four** reasons why taxation is desirable in a country **(4mks)**
19. Describe **three** channels that can be used to distribute coffee from Kenya to a consumer in USA **(4mks)**
20. Highlight **four** reasons that have prompted Kenya to be an active member of regional trade bloc"s such as (Comesa) **(4mks)**

21. Highlight **four** ways in which the county government has contributed to economic development in the country **(4mks)**
22. The following transactions relate to Robbin Traders for the month of October 2008 .

    Oct 2: Sold goods for shs. 25,000 cash
    Oct 3: Received a cheque for shs. 39,000 from Kiplangat , a debtor after allowing a cash discount of shs. 2,000
    Oct 10: Received shs. 19,600 cash from Kariuki a debtor after allowing him a 2% cash discount
    Oct 12: Deposited shs. 9,000 cash to Bank

    Enter the above transactions in the cash receipt Journal of Robbin Traders
23 Highlight **four** barriers associated with written communication **(4mks)**
24. Outline **four** circumstances under which deferred payment may be appropriate to the seller **(4mks)**
25. Give **four** reasons why a firm may not realize any benefits from free publicity **(4mks)**

KIRINYANGA
SCHOOL BASED FORM FOUR EXAMINATION
JULY – AUGUST 2023
BUSINESS STUDIES
PAPER TWO 565/2
TIME: 2 ½ HOURS

Answer any five questions

1 a) Explain **five** factors that would influence the amount of money an individual may hold for transaction. **(10mks)**
b) Outline **five** services that wholesalers can offer to a producer **(10mks)**

2 a) Explain **five** ways of making face to face communication effective **(10mks)**
b) Since the year 2013 many small business in Kenya have expanded and grown into large enterprises. Discuss **five** causes of business success **(10mks)**

3. a) With help of a well labeled diagram , explain the effect of the shift of the demand curve towards the right on the equilibrium price and quantity **(12mks)**
b) Explain the following types of Inflation
Demand pull inflation
Cost push inflation
Imported inflation
Structural inflation **(8mks)**

4. a) Explain **five** characteristics of property Insurance **(10mks)**
b) Discuss **five** measures that the government may take to improve the volume of exports in the country, **(10mks)**

5. a) Explain at least **five** advantages of an open plan office layout **(10mks)**
b) Kiriko traders started a business with shs 300,000 cash at bank on 1st July 2016
During the first week ended on 7th
July 2016 the following transaction took place
July 2nd withdrew shs 100,000 from the bank for office use
July 4th Bought stock on credit worth shs. 53,000 from Musa traders
July 6th Withdrew shs. 10,000 from the bank for private use
July 8th Purchased a computer worth shs. 20,000 by cheque
July 10th Paid Musa traders shs. 12,000 by cash

Required
Open the relevant ledger, accounts and record the above transactions.
Balance the ledger accounts **(10mks)**

6. a) Explain five circumstances under which a partnership may be dissolved (10mks)
b) The following trial balance was extracted from the books of Sagana Enterprises on 31st May 2014

SAGANA ENTERPRISE
TRIAL BALANCE
AS AT 31ST MAY 2014

	Dr.	Cr.
Gross Profit		36000
Carriage Inwards	4000	
Debtors	70000	
Premises	95000	60,000
Creditors		
Motor vehicles	113,000	
Drawings	55, 000	
Salaries	28, 000	
General Expenses	53,000	
Bank	55, 000	
Commission received		12000
Capital		390 000
Stock	25000	
	498000	498000

Required to prepare
(i) Profit and loss account for the year ended 31st may 2014 (3mks)
(ii) Balance sheet as at 31st may 2014 (9mks)

SUNSHINE SECONDARY SCHOOL
BUSINESS STUDIES
PAPER 1
2023
2 HRS

1. Outline five disciplines incorporated in the business studies course (5mks)
2. State four characteristics of departmental stores (4mks)
3. List four types of partners in a partnership formed by professionals (4mks)
4. Highlight four factors that may cause a shift in supply curve to the left (4mks)
5.

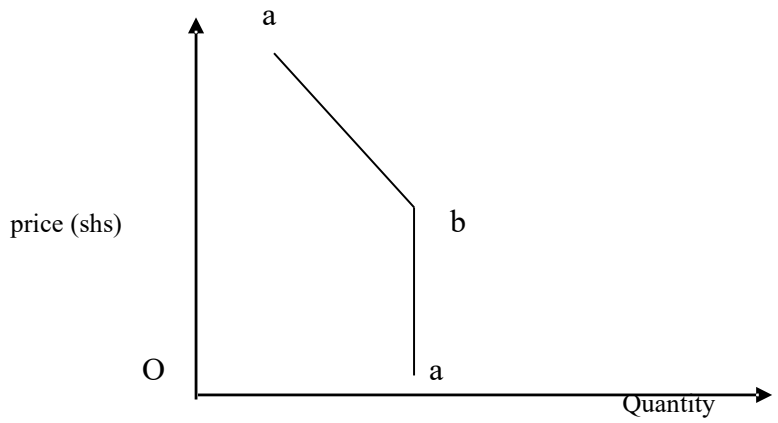

Use the diagram below to answer the questions that follow.

a) Identify the market structure to which the diagram belong (1mk)
b) Name the parts labelled (2mks)
   i)"a"
   ii)"b"
c) State one reason why the price in the above diagram is rigid (1mk)
6. Outline three motives for liquidity preference (3mks)
7. State four consequences of poor arrangement of goods in a warehouse (4mks)
8. Complete the following table by filling in the blank spaces (4mks)

PROFIT	DRAWINGS	INITIAL CAPITAL	ENDING CAPITAL
SHS	SHS	SHS	SHS
a)_____	5000	200,000	250,000
b) 40,000	_____	350,000	380,000
c) 50,000	15,000	_____	400,000
d)60,000	10,000	500,000	_____

9. The following cash book was prepared by unqualified book-keeper. Identify four errors made in it. (4mks)

DR **CASH BOOK** **CR**

Date	Details	LF	Amount (shs)	Date	Details	LF	Amount (shs)
2014				2014			
Jan 1	Bal b/d		100,000	Jan. 2	Sales		50,000
Jan. 4	Wages		5,000	" 7	Purchases		4,000
" 5	sales		25,000	" 10	Salaries		7,000
				"12	Rent received		8,000
				" 12	Bal c/d		61,000
			130,000				**130,000**
Jane. 12	Bal. b/d		**61,000**				

10. State four reasons why taxation is desirable in a country (4mks)
11. Basing your knowledge on financial ratios, complete the following table (4mks)

Opening stock	Closing stock	Net purchases	Cost of goods sold	Net sales	Gross profit	Average stock	R.O.S.T.O
a)	50,000	170,000	240,000	b)	300,000	c)	d)

12. Highlight four reasons why human wants may not be fully satisfied (4mks)
13. State four reasons that may make a firm to use competitive advertising (4mks)
14. Outline four circumstances under which a commodity may be distributed directly to the consumers (4mks)

CONTACT US ON:
WhatsApp/Call or Text: 0724351706/0726960003
EMAIL: Goldlitepublishers@gmail.com

15. State four challenges that a country with a young population experiences (4mks)
16. Identify the rewards of the following factors of production (4mks)

	FACTOR	REWARD
a)	Limestone	_____
b)	Doctor	_____
c)	Tractor	_____
d)	Landlord	_____

17. State four methods that the government of Kenya may use to protect its infant industries (4mks)
18. State four circumstances under which a firm would be located near the source of raw materials (4mks)
19. A car and a garage was insured for shs. 1,500,000 instead of shs. 2000,000. Later the property was destroyed and a loss of shs. 1000,000 was suffered. Determine the amount of claim, giving a reason for your answer. (4mks)
20. Outline four features of a transport means that can be described as efficient (4mks)
21. Classify the following staff as under: Senior, Junior, or Subordinate (4mks)

	STAFF	CATEGORY
a)	Clerk	_____
b)	Accountant	_____
c)	Personal Secretary	_____
d)	Messenger	_____

22. Outline four roles of Kenya Bureua of standards in Consumer protection (4mks)
23. State four advantages of books of original entry (prime books) to a business (4mks)
24. Highlight four problems encountered when a development plan is to be implemented (4mks)
25. Give the long forms of the following abbreviations as used in National Income (4mks)

a). NNP……..
b). NDP…….
c) GNP…….
d) GDP……

SUNSHINE SECONDARY SCHOOL
565/2
BUSINESS STUDIES
2023
TIME: 2½ HOURS

1. a) Explain six contributions made by the insurance industry in the economy (12 mks)
   b) Explain any four fiscal policy measures adopted by the government to control inflation (8 mks)
2. a) Outline five benefits that would accrue to a country that encourages Entrepreneurship (10 mks)
   b) The following information relates to Kianyaga Stores for the year ended 31st December 2013

Opening stock	150,000
Closing stock	230,000
Bank	30,000
Cash	40,000
Current liabilities	500,000
Sales	920,000
Margin	25%
Expenses	15% of sales

   Determine:
   i) Gross profit (2 mks)
   ii) Cost of sales (2 mks)
   iii) Mark-up (1½ mks)
   iv) Purchases for the year (2 mks)
   v) Net profit (2½ mks)
3. a) A certain businessman needs to place an order with his suppliers. Explain to him any five factors that he should consider before choosing the appropriate means of communication (10 mks)
   b) Explain five adjustments that need to be made in national income accounting when using the expenditure approach (10 mks)
4. a) Outline four differences between perfect competition and monopolistic competition (8 mks)
   b) Explain six ways in which the central bank acts as a banker to the government (12 mks)
5. a) Explain five advantages of landscape office layout (10 mks)
   b) Explain five errors that do not affect the balancing of a trial balance (10 mks)

NAIROBI JOINT EVALUATION TEST.
Kenya certificate of Secondary Education
565/1
BUSINESS STUDIES
PAPER 1
2023
TIME: 2 HRS

1. Identify four elements of internal business environment that may positively influence the performance of business. (4mks)
2. Highlight four features of oligopoly market structures. (4mks)
3. Explain the meaning of the following terms as used in insurance. (4mks)
   a) Speculative risk
   b) Surrender value
4. The following features relate to warehousing. Indicate the most suitable type of warehousing described. (4mks)
   i) Mostly situated entry points and are available at a fee.....
   ii) Warehouse designed to suit ones particular needs.....
   iii) Used to store locally produced goods until excise duty is paid.....
   iv) Warehouse used to store non dutiable goods originating from within or outside the Country.....
5. State any four types of advertising (4mks)
6. Given below is a table showing the market demand for a commodity from 1996 to 2000

Year	Quantity demanded
1996	100,000
1997	120,000
1998	200,000
1999	250,000
2000	270,000

   Outline four factors that have contributed to the trend in the demand from 1996 . (4mks)
7. Give four errors that may cause a trial balance not to balance. (4mks)
8. State four internal diseconomies of scale in a firm. (4mks)
9. The following is a table of activities. Name the utility that is created by each activity. (4mks)

Activity		Utility
i.	Making chairs from timber	
ii.	Shopkeepers selling sugar to consumers	
iii.	Pharmacist delivering milk to a hospital	
iv.	Delivering milk to consumers early in the morning	

10. Highlight four ways in which partners may be classified giving an example in each case. (4mks)
11. For each of the following cases, name the motive for holding money. (4mks)

Case	Motive
i) To meet daily transport expenses	_____
ii) To meet any unforeseen circumstances	_____
iii) To pay for daily food requirements	_____
iv) To take advantage of anticipated future fall in prices	_____

12. State whether each of the following transactions will increase, decrease or have no effect on the business capital.(4mks)

Transaction		Effect on capital
i)	Bought stock on credit	
ii)	Owner withdrew some goods for personal use	
iii)	Business made profit during the year	
iv)	Paid wages by cheque	

13. The following information relates to Mwangi traders for the month of August 2008

Opening stock	Sh 40,000
Purchases	Sh 46,000
Carriage inwards	Sh 2,100
Closing stock	Sh 22,500

   Goods are usually sold at a mark up of 20%.
   Required : Prepare a trading account for the month ended 31st August 2008. (5mks)
14. Outline four emerging trends in office management. (4mks)
15. State four circumstances under which lowering prices will not lead to an increase in the quantity demanded of a product. (4mks)

16. Highlight four principles of co-operative societies. (4mks)
17. State four ways in which the government may control monopoly power. (4mks)
18. State four factors that determine the size of a country‟s national income. (4mks)
19. Highlight four circumstances under which cash payment would be preferred to cheque payment. (4mks)
20. Outline four reasons why a debit note may be sent to a buyer. (4mks)
21. Outline four ledger accounts used for recording stock. (4mks)
22. Classify each of the following accounts as real, nominal or personal. (4mks)

Account		**Classification**
i)	Dividends	
ii)	Kariuki a debtor	
iii)	Motor vehicle	
iv)	Motor vehicle expenses	
v)	Provision for depreciation on motor vehicle	
vi)	Capital	
vii)	Profit and loss	
viii)	Premises	

23. Highlight four ways in which production activities may negatively impact on community health. (4mks)
24. Highlight four circumstances under which a proforma invoice may be used. (4mks)
25. State three means of payment used in home trade. (3mks)

NAIROBI EVALUATION TEST
Kenya certificate of Secondary Education

565/2
BUSINESS STUDIES
PAPER 2
2023
TIME: 2 ½ HRS

Answer any five questions

1. a) Using a table explain **five** differences between cooperatives and companies. (10mks)
   b) High dependency ratio on the few employed is a problem affecting most countries in the world. Explain **five** measures that each country can use to solve the problem. (10mks)
2. a) Explain **five** factors that can lead to a monopoly market structure. (10mks)
   b) Explain **five** ways how the manufacturers enhance consumer protection. (10mks)
3. a) Explain the measures the central bank can use to regulate money supply. (10mks)
   b) The government of Kenya has found it beneficial to reduce its participation in business activities. Explain **five** benefits of this . (10mks)
4. a) The trial balance below was extracted from books of Dosho stores on 30th April,2009

DOSHO STORES

TRIAL BALANCE AS AT 30TH APRIL, 2009

Details	Dr (ksh)	Cr (ksh)
Sales and Purchases	14,000	214,000
Returns	4,000	8,000
Carriage inwards	3,500	
Carriage outwards	4,200	
Stock (1/5/2007)	10,000	
Discount	6,800	9,400
Electricity	4,500	
Salaries	8,600	
Motor vehicle	300,000	
Debtors and creditors	14,000	41,000
Cash in hand	15,000	
Capital		112,200
	384,600	384,600

Additional information;
Stock on 30th April, 2009 was valued at Ksh. 6500.
Required; Prepare, a trading profit and loss account for the year ended 30th April, 2009. (12mks)
   b) Explain **four** differences between general property insurance and life insurance. (8mks)
5. a) Explain **five** merits of direct tax. (10mks)
   b) Explain **five** ways how division of labour and specialization enhances business performance. (10mks)
6. a) The following transactions relate to Makindu bookshop for the month of April 2008
   April 1.Makindu bookshop had cash in hand of Ksh. 15,000 and cash at bank Ksh. 40,000.
   2. Abdul settled his debt of Ksh.10,000 less 20% discount.
   9. Makindu paid house rent of Ksh. 4,000 by cash.
   12.Cash sales of Ksh. 14,000
   14. Brought into the business a personal computer worth Ksh. 20,000
   17. Purchased furniture worth Ksh. 3,000 by cheque
   18. Withdrew Ksh. 2,000 from bank for business use.
   19. Settled Asenath"s debt of Ksh. 4,000 by cheque after being allowed 5% cash discount
   20. Received Ksh. 6,000 cash from Njeri, a debtor.
   21. Kambu paid Ksh. 4,000 by cheque after being allowed a discount of 20%
   25. Deposited Ksh. 1,700 in the bank from Private sources.
   26. Paid Ksh. 4000 to Ali and Ksh. 3000 to Amos after receiving a cash discount of 2% and 3% respectively.
   30. Banked all the cash except Ksh.1000.
   Required: Prepare a three column cash book duly balanced for the month of April 2008.
   b) Explain any **four** business macro- environment factors showing how factor affects business operations. (8mks)

MURANGA EXTRA COUNTY TRIALS 565/1
BUSINESS STUDIES
PAPER 1
TIME: 2 HOURS
JULY/AUGUST

1. Identify **four** types of businesses activities. (4 marks)
2. State **four** differences between goods and services. (4 marks)
3. List **four** types of utilities created by production activities. (4 marks)
4. Match the functions below with the machine as used in the office; (4 marks)
   Communication, reproduction, filing and mailing.
5. Highlight four characteristics of capital of capital as a factor of production. (4 marks)
6. Explain briefly the following trends in form of business units. (4 marks)
   i) Franchising_____
   ii) Globalization_____
   iii) Holding companies_____
   iv) Check off system_____

7. State **four** factors to consider before a trader offers credit to a customer. (4marks)
8. State **four** reasons why there is need for consumer protection. (4 marks)
9. State **four** external diseconomies of scale. (4 marks)
10. State the type of ledger account in which each of the following relate. (4 marks)

Account	Type of ledger account
a) Interest received	
b) Customer	
c) Furniture	
d) Drawings	

11. State **four** essentials of effective communication. (4 marks)
12. State **four** reasons why a manufacturer decides to use a long chain of distribution. (4 marks)
13. State **four** factors that may limit the use of modern technology in a business office (4 marks)
14. Outline **four** current trends that the government of Kenya has encouraged in the transport sector (4 marks)
15. State **four** limitations of delocalization of firms. (4 marks)
16. The information given below was extracted from books of accounts of Tenda Traders as at 30th June 2015.

	Sh.
Land and building	450,000
Motor vehicles	640,000
Debtors	30,000
Creditors	80,000
Bank over drafts	400,000
Net profit	104,000
Drawings	104,000
Capital	?

Using the information above, prepare Tenda Traders Balance Sheet as at 30th June 2015. (4 marks)

17. Outline **Four** principles of cooperative societies. (4 marks)
18. Record the following transactions in the general journal (journal proper) that took place on January 2015 for Kiprono traders (4 marks)
    (i) On January 6th Kiprono traders bought a motor van worth shs 400000 on credit from general motors.
    (ii) On January 10th Kiprono traders sold a file cabinet to Mokaya traders on credit for sh 36000.
    (iii) On 15th January kiprono traders donated maize flour worth ksh 20000 to a home for the elderly from business stock.
    (iv) On 20th January kiprono converted his personal machinery to business property worth ksh 32000.
19. The following balances were extracted from the books of Kaz Traders as 31st July 2014.
    Current Assets 320,000
    Capital 525,000
    Net profit 95,000
    Creditors 88,200
    Accrued expenses 10,800

    (a) Working capital (2 marks)
    (b) Return on capital (2 marks)

20.

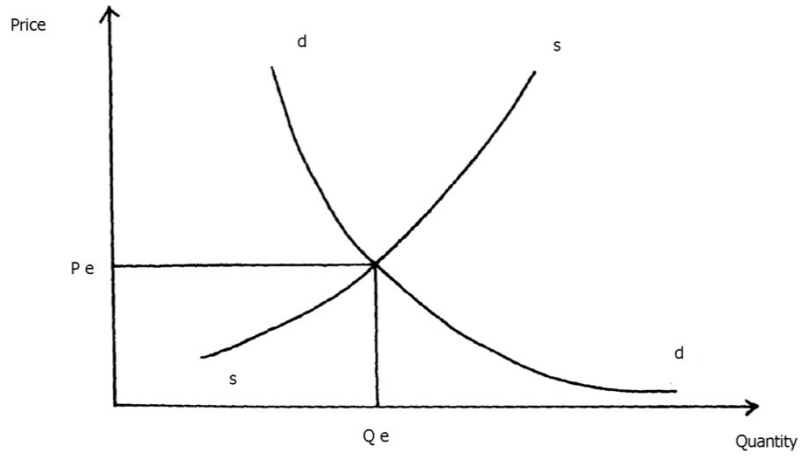

The following diagram shows demands and supply carve of commodity.

State **four** things that will happen if the supply of the commodity is increased while demand remains constant.(4 marks)

21. State **four** features of perfect competition. (4 marks)
22. Highlight the four elements of demand for a particular commodity (4 marks)
23. For each of the following transaction of Kinyua traders, identify the source document and the Books of original entry in which the information is recorded. (4marks)

transaction	**Source document**	**Books of original entry**
(a) he bought goods worth ksh 40000 on credit from jitahidi traders		
(b) kinyua returned some goods to jitahidi traders worth ksh 2000.		
(c) Peter a customer bought goods worth ksh 5000 on credit.		
(d) Peter returned goods worth ksh 1000 to kinyua traders.		

24. State **four** functions of money. (4 marks)
25. State any **four** book keeping errors that may not be disclosed by trial balance. (4 marks)

MURANGA EXTRA COUNTY TRIALS 565/2
BUSINESS STUDIES
Paper 2
Time: 2½ Hours
JULY/AUGUST

1. (a) **Explain** negative effects of any five macro environmental factors on a business. (10 marks)
   (b) Explain **any five** features of a good filing system. (10 marks)
2. (a) Explain **five** measures that Kenya can take to solve the problem of unemployment. (10 marks)
   (b) Explain **five** money transfer facilities offered by commercial banks. (10marks)
3. (a) Discuss **five** factors which influence entrepreneurship practices in Kenya. (10 marks)
   (b) Explain **five** differences between monopolistic market structure and monopoly market structure. (10 marks)
4. (a) Explain **five** principles of insurance. (10 marks)
   (b) Outline **five** roles of warehouses in the production process. (10 marks)
5. (a) Highlight **five** short comings encountered in measuring National income in Kenya (10 marks)
   (b) Describe **five** ways in which the price of a product can be determined in market. (10 marks)
6. (a) Explain **five** differences between public corporation and public limited companies. (10 marks)
   (b) The following balances were extracted from the books of Benta traders for the year ended 31st December 2016.

	Kshs
Debtors	160,500
Rent received	36,000
Motor vehicles	850,000
Creditors	90,200
Furniture	260,500
Drawings	61,000
Salaries	120,000
Rent paid	18,200
Bank overdraft	120,000
Cooperative loan	400,000
Discount received	24,000
Gross profit	650,000
Stock	85,500
Electricity expenses	6,000
Loan interest expense	60,000
Carriage on purchases	12,000
Discount allowed	16,000
Carriage on sales	17,240
Commission paid	4,200

Required

a) Benta traders profit and loss accounts for the period ended 31st December 2016. (6 marks)
b) Calculate.
   i) Current ratio. (2 marks)
   ii) Return on capital employed. (2 marks)

CENTRAL KENYA NATIONAL SCHOOLS JOINT
565/1
BUSINESS STUDIES
PAPER 1
TIME: 2 HRS

1. Highlight four external factors that may positively influence the operation of a business (4mks)
2. Outline four reasons why choice is crucial in satisfaction of human wants. (4mks)
3. Labour is one of the key inputs in production. List down four possible rewards of labour. (4mks)
4. Highlight four factors that slow down entrepreneurial development in Kenya. (4mks)
5. Highlight four circumstances under which a trader would hire instead of purchasing an office machine. (4mks)
6. Outline five new trends in office organization today. (4mks)
7. Highlight four advantages of hire purchase to a buyer. (4mks)
8. Outline four limitations of consumers association. (4mks)
9. The following are examples of various terminologies used in transport. Name the elements associated with each example

Example	Element
Bus stop	
Bicycles	
Canals	
Animal power	

(4mks)

10. Write four reasons why mobile phones have become very popular. (4mks)
11. State four benefits that a government gets from a bonded warehouse. (4mks)
12. Highlight four circumstances under which an insurance company may re-insure (4mks)
13. Outline four demerits of personal selling. (4mks)
14.

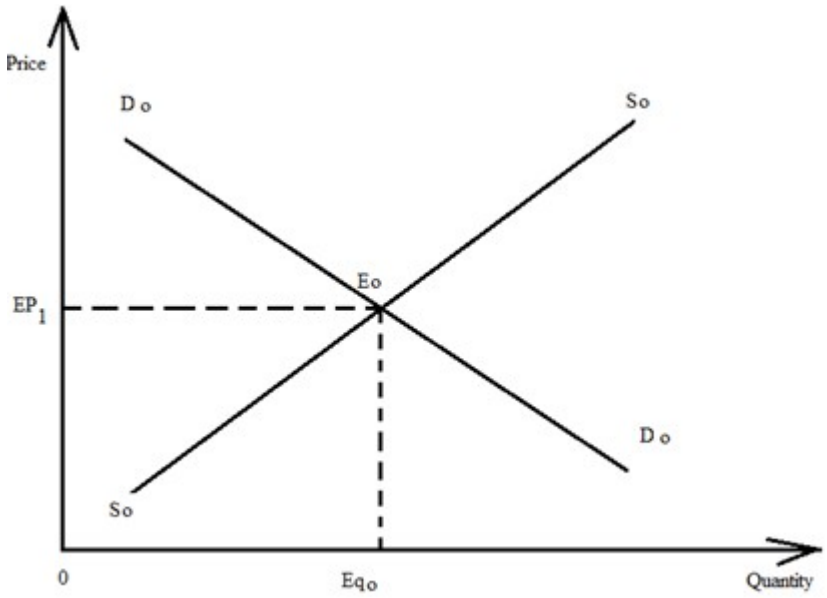

The diagram below shows normal demand and supply curves of maize in Uganda. On the diagram show the new equilibrium point, equilibrium price and equilibrium quantity as a result of negative change of consumer taste and preference towards maize.

15. Outline four diseconomies of scale which an expanding firm may experience. (4mks)
16. Give four disadvantages of long chain of distribution of goods to a buyer. (4mks)
17. The following are some of items that are included in the measurement of National Income
    a) Output of individual firms
    b) Government wage bill
    c) Income from government organization
    d) Investment by private firms
    e) Net foreign trade earnings
    f) Private consumer expenditure

    List those items that are used in expenditure approach (4mks)
18. Kenya power is only company that distributes power in Kenya. Highlight five characteristics of the type of market structure in which the firm operates. (4mks)

19. On 1st February 2008, Bonet traders had Kshs. 3250 in the bank and Kshs. 1240 cash in hand. During the week, the following transactions took place;

Feb. 2	Bought stock Shs. 1500 paying by cheque
Feb. 3	Cash sale Shs. 15,000 were made
Feb. 4	Banked Shs. 9800
Feb 7	Bought stock worth Shs. 2000 on credit
Feb. 8	Took all the money in the cash box to the bank leaving a balance of Shs. 1000 only. Prepare a two column cash book (4mks)

Dr Cr

Date	Details	Cash	Bank		Date	Details	Cash	Bank

20. Outline four uses of general journal (4mks)
21. The following information relates to Iten traders for the year ended 31/12/2008

Margin	20%
Sales	400,000
Carriage on sales	60,000
Commission income	20,000

Calculate

a) Mark up percentage
Net profit of Iten traders for the year ended 31/12/2008 (4mks)

22. Highlight four functions of money (4mks)
23. State any four causes of demand-pull inflation (4mks)
24. State four canons of government expenditure (4mks)
25. Name four factors that may hinder export promotion in Kenya (4mks)

CENTRAK KENYA NATIONAL SCHOOLS JOINT
565/2
BUSINESS STUDIES
PAPER 2
TIME: 2 HRS

1. a) Explain five ways firms stand to benefit as a result of the competition of the Standard Gauge Railway in addition to Thika Super highway (10mks)
   b). Explain five ways in which Kenya can benefit from its natural resource endowment (10mks)
2. a) Underscore five circumstances that may lead to dissolution of a public limited company. (10mks)
   b) With the aid of a well labeled diagram, explain the effects of an increase in supply while holding demand constant (10mks)
3. a) Discuss the measures that a wholesaler would take to ensure smooth functioning of his/her warehouse? (10mks)
   b) Explain the five problems Kenya faces as it implements its vision 2030 strategic plan. (10mks)
4. a) Explain five causes of balance of payment deficit in developing countries (10mks)
   b) A country is experiencing a high national income but the welfare of its citizens is not good. Discuss five factors that can account for this. (10mks)
5. a) Explain five measures that can be taken by the government to solve the problem of unemployment in Kenya. (10mks)
   b) The following balances were extracted from the ledger of Kamau Traders on 31st Dec. 2016

Details	Amount (Kshs)
Capital	470,400
Debtors	24,500
Creditors	63,000
Discount received	8,830
Discount allowed	6,230
Carriage outwards	14,280
Salaries	25,950
Rent	22,400
General expenses	12,950
Telephone	8,400
Drawings	23,200
Cash at bank	105,100
Cash in hand	42,600
Motor vehicle	560,000
Furniture	64,500
Closing stock	24,500
Gross profit	392,380

Required
i) Prepare profit and loss account for the year ended 31st Dec 2016 (4 ½ mks)
ii) Balance sheet as at that date. (5 ½ mks)

6. a) Explain five measures that the government of Kenya has put in place to protect consumers from unscrupulous business practices. (10mks)
   b) Record the following transactions in the relevant ledger accounts

1st Jan 2016:	Jomo started a business with Shs. 1,000,000 in cash
2nd Jan 2016:	Bought motor van for Shs. 300,000 cash
4th Jan 2016	Bought fixtures on credit from Kinyua worth shs. 100,000
5th Jan 2016	Paid Kinyua Ksh. 50,000 cash
6th Jan 2016	Bought stock on credit from John for 4,000
7th Jan 2016	Sold goods worth Sh. 2,000 to Wanjiru on cash
8th Feb 2016	Returned fixtures worth Shs. 500 to Kinyua
11th Feb 2016	Sold an old machine to Wanjau on credit worth 1,000
15th Feb 2016	Bought goods worth shs. 5000 from Njeru on credit
18th Feb 2016	Returned goods worth Sh. 500 to Njeru

KIGUMO
565/1
BUSINESS STUDIES
PAPER 1
JULY/AUGUST -2023
TIME: 2 HOURS

1. Outline four characteristics of services (4mks)
2. State four circumstances under which one may decide to start a personal business. (4mks)
3. Highlight four ways in which consumers may protect themselves against exploitation by traders. (4mks)
4. Highlight four advantages of advertising to the consumer. (4mks)
5. Outline four methods used to determine price other than demand and supply. (4mks)
6. Outline four circumstances in which a firm may acquire monopoly power. (4mks)
7. Indicate in which ledger each of the following accounts are maintained. (4mks)

Account	ledger
(i) Kamau (creditor)	
(ii) Machinery	
(iii) Rent	
(iv) Capital	

8. State four sources of government revenue for development expenditure. (4mks)
9. The cost of consumer goods and services for a representative basket of an average family is given below

Year	2014	2015
Prices	shs 1,200	shs 1,800

Determine the consumer price index using 2014 as the base year. (4mks)

10. The following information was extracted from the books of Magu Traders on 30th June, 2016.

Item	Shs.
Purchases	720,000
Opening stock	165,000
Closing stock	?
sales	960,000

Mark up. 25%
Prepare the trading account of Magu Traders for the year ended 30th June 2016. (5mks)

11. Outline four characteristics of oligopoly. (4mks)
12. Highlight four factors that contribute to dominance by direct production in developing countries. (4mks)
13. Outline four ways in which the economic environment can influence the operation of a business. (4mks)
14. List four ways in which the standard gauge railway (SGR) will boost the economy of Kenya when it becomes operational. (4mks)
15. Highlight four reasons why modern business organizations are preferring landscape office layout. (4mks)
16. State four factors that makes National income figures not reliable for use to compare standards of living of different countries. (4mks)
17. Saccos are becoming increasingly popular in Kenya today. List any four factors which could be contributing to this. (4mks)
18. Give any four distinguishing features between commercial bank and non-bank financial institution. (4mks)
19. Indicate with a tick(√) whether the following transaction will increase (+), decrease (-) or have no effect (NE) on the balance sheet totals. (4mks)

No.	Transaction	Effect on totals		
a	Owners brought in personal furniture worth shs4,500 to be used in business.			
b	Paid bank loan amounting to shs50,000 by cheque			
c	Received shs 25,000 from a debtor in cash			
d	Took some goods worth shs7,500 for use by family.			

20. Outline any four disadvantages of written communication. (4mks)
21. State four negative implication of rapid population growth. (4mks)
22. List four characteristics of chain stores. (4mks)

23. State the use of the following documents in international trade. (4mks)
    (i) Letter of hypothecation
    (ii) Freight note
    (iii) Commercial invoice
    (iv) Bill of landing.
24. State four problems that are encountered at formulation stage of a development plan. (4mks)
25. State the source documents that would be used to record transaction in each of the books of original entry. (4mks)

No.	Books of original entry	Source document
a	Cash receipt journal	
b.	Purchases return journal	
c	Sales journal	
d	Petty cash book.	

KIGUMO
565/2
BUSINESS STUDIES
PAPER 2
JULY/AUGUST 2023
2 ½ hours

1. (a) Explain **five** factors which may lead to business success. (10mks)
   (b) Hassan Juma"s truck was involved in an accident and was extensively damaged. However, despite having a policy with an insurance company, he was not compensated. Explain any **five** reasons that may have contributed to this. (10mks)
2. (a) Explain **five** trends that have been observed in forms of business units recently. (10mks)
   (b) The demand for motorcycles has increased in the last five years. Explain five factors that would have lead to this trend. (10mks)
3. (a) Outline **five** benefits of bonded warehouse to the government of Kenya. (10mks)
   (b) Explain any **five** types of direct tax. (10mks)
4. (a) The following information was extracted from the books of Maneno Traders in the month of January 2016.

January 1	Had cash in hand shs.20,500 and a bank overdraft of shs.9,200
January 2	Bought goods for sale shs12,400 in cash.
January 4	Made cash sales shs.13,800
January 5	Received a cheque shs22,800 from Samson after 5% cash discount.
January 8	Received shs.6,700 from Kamau in cash.
January 10	Deposited shs18,000 from cash till to the business account.
January 12	Settled Njoro"s account of shs 15,000 after 2% cash discount by a cheque
January 28	paid water bills by cheque shs 1,400.
January 30	Received shs10,800 in cash from Tana Traders after a cash discount of Shs.1,200.

   Prepare a duly balanced three column cashbook. (10mks)
   (b) Explain **five** roles played by intermediaries in the chain of distribution. (10mks)
5. (a) Small scale firms continue to exist despite of the advantages of large scale operation. Explain **five** reasons that may account for this. (10mks)
   (b) Explain **five** reasons that may make a county adopt a protectionism policy. (10mks)
6. The following trail balance was obtained from the books of Kathiani traders as at 31st December 2013

Kathiani traders
Trail balance
as at 31st December, 2013

Name of account	DR	CR
Land and buildings	500,000	
Capital		940,000
Plant and machinery	200,000	
Motor vehicles	300,000	
10years bank loan		200,000
2 years I.C.D.C loan		100,000
Stock	100,000	
Debtors	60,000	
Creditors		60,000
Accrued expenses		20,000
Cash at bank	100,000	
Cash in hand	20,000	
Drawing	40,000	
	1,320,000	1,320,000

Required :
(i) Prepare a balance sheet as at 31.12.2013 (7mks)
(ii) Determine
   (a) Working capital
   (b) Capital employed
   (c) Borrowed capital.
(b) Outline five measures that Kenya may take to reduce the level of inflation. (10mks)

CONTACT US ON:
WhatsApp/Call or Text: 0724351706/0726960003
EMAIL: Goldlitepublishers@gmail.com

GITUAMBA LAIKIPIA
565/1
2023
BUSINESS STUDIES
PAPER 1
TIME: 2 HOURS

1. Give **four** features of departmental stores. (4mks)
2. Mention four roles played by intermediaries in the chain of distribution. (4mks)
3. State four factors that encourage entrepreneurship in Kenya (4mks)
4. State four features of open office plan layout. (4mks)
5. Highlight four reasons why the government issues trading licenses to traders. (4mks)
6. State four factors to be considered in determining the premiums to be paid in life assurance (4mks)
7. Give four merits of a current bank account. (4mks)
8. Outline four emerging trends in office management. (4mks)
9. The following is a cash book that was extracted from Manyatta traders for the month of February 2009.

Manyatta Traders
Cash Book for the month of February 2009

DR (Receipts)						(Payments) CR				
Date	Particulars	Disc all	Cash	Bank		Date	Particulars	Disc Rec	Cash	Bank
2004						2004				
Feb 1	Bal. b/d		2,000	5,000		Feb 15	Bank c_1		15,000	
" 12	Wanjala	1,000	19,000			" 26	Njeru	850		17,000
" 15	Cash c_1			15,000		" 27	Bal. c/d		6,000	3,000
		1,000	21,000	20,000				850	21,000	20,000
"27	Bal. b/d		6,000	3,000						

Describe the transactions which took place on the dates given below. (4mks)
(i) February 1
(ii) February 12
(iii)February 15
(iv) February 26

10. Highlight four reasons why the governments levy taxes. (4mrks)
11. Outline four differences between whole life insurance policy and endowment insurance policy. (4mks)
12. Outline four disadvantages of a landscape office layout. (4 mks)

13. . Highlight four differences between whole life policy and endowment policy. (4 mks)
14. Highlight four reasons why economic planning is important to a country. (4mks)
15. Mention four indicators which show that a country has undergone economic development. (4mks)
16. State four limitations of billboards as a tool of product promotion. (4mks)
17. Give the difference between the following classes of goods. (4mks)
    a) Shopping and convenience goods.
    b) Material and non-material goods.
18. Highlight four functions of advertising agencies to an advertiser. (4 mks)
19. State four negative effects of hyperinflation (4 mks)

20. The Smart Business Ltd had the following information for the year ended 31st December 2012.

	Shs.
Bicycle	3,000
Debtors	2,000
Premises	50,000
5 year Bank loan	20,000
Creditors	5,000
Furniture	7,000
Stock	10,000
Cash at hand	4,000

Prepare a balance sheet as at 31st December 2012. (4mks)

21. Highlight four qualities needed of a commodity to function as money. (4mks)
22. The table below shows items related to the measurement of national income. Name the measurement approach applicable to each item. (4mks)

ITEM	MEASUREMENT APPROACH
1. Receipt for transport income	
2. Government investments	
3. Net foreign trade balances	
4. Grinding maize into flour	

23. List four distinctive feature of a tied shop. (4mks)
24. State four requirements of opening a bank account. (4mks)
25. From the following information given below plot a supply curve. (4 marks)

Price (sh)	Quantity supplied (kg)
40	85
35	70
30	60
25	45
20	40
15	25
10	10

GITUAMBA LAIKIPIA
565/2
BUSINESS STUDIES
2023
Paper 2
June/July 2023

1. a) Explain **five** external factors that influence the success of a business. (10mks)
   b) Discuss **five** advantages of a bonded warehouse. (10mks)

2. a) Outline five roles of warehouses in the production process. (10 mks)
   b) Explain five ways through which the national income statistics can be used in a country. (10 mks)

3. a) Explain five circumstances under which oligopoly market structure may arise. (10mks)
   b) Explain five disadvantages of using SMS (Short Text Messages) in mobile mobile telephones. (10mks)

4. a) Ordinary shares and debentures are both sources of capital to limited liability companies. Outline five differences between the two. (10mks)
   b) Explain any five factors that may cause a decrease in supply of a commodity in the market. (10mks)

5. a) Explain five factors that would account for a shift in the supply curve to the left. (10 mks)
   b) Explain five conditions that would be fulfilled in order for an insurance. Contract to operate legally. (10mks)

6. a) Explain five uses of a business plan to an entrepreneur. (10mks)
   b) Discuss five ways that the government can use to promote local trade. (10 mks)

IMENTI CENTRAL
565/1
BUSINESS STUDIES
PAPER 1
FORM FOUR
END OF TERM TWO EXAM 2023

1. State four problems faced by consumers in satisfying human wants. (4mks)
2. Highlight four reasons why public relation is a popular way of product promotion among banks. (4mks)
3. List four advantages of indirect tax. (4mks)
4. Outline four characteristics of under development. (4mks)
5. Highlight four ways in which a legal-political environment can negatively impact on entrepreneurs. (4mks)
6. State four factors to be considered when determining premiums to be paid in life assurance. (4mks)
7. State four reasons that may prompt an investor to locate his firm near the market. (4mks)
8. For each of the following transaction, indicate with a tick ( ) in the space provided, whether it will increase, decrease or have no effect on the balance sheet totals.

	Transaction	Effect on balance sheet totals		
		Increase	Decrease	No effect
a)	Investing more cash into the business			
b)	Paying creditors in cash			
c)	Buying furniture in cash			
d)	Paying a creditor using money from private sources			

9. Outline four conditions that would necessitate the writing of a credit note. (4mks)
10. Highlight four roles played by intermediaries in distribution chain. (4mks)
11. The following transactions relate to Kiringeti stores as at 28th February 1998. Balance from the previous day, cash sh. 4,000 Purchased stock on credit from Jaredi sh. 100,000 withdrew sh, 2000 from office cash and deposited it into the bank.
    Required
    Enter the above transactions in the appropriate ledger accounts. (5mks)
12. Outline four factors that may contribute to the ineffectiveness of a warehouse. (4mks)
13.

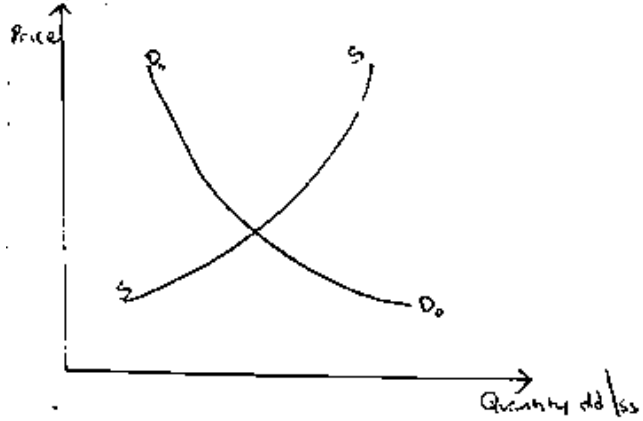

The graph given below represents the demand and supply curves of maize.

    State the effect of a shift of demand curve to the right.
14. List four problems faced by countries that engage in direct production. (4mks)
15. State the term given to each of the following disciplines in business. (4mks)
    a) Study of how man strives to satisfy his unlimited wants using the limited resources
    b) Study of two process of identifying a business opportunity and acquiring resources to start and operate a business.
    c) Study of trade and aids of trade. …
    d) Refers to a systematic way of recording business activities which are used for decision making.
16. Journalize the following credit purchases credit purchases from 2010 December
    1: Anwar, invoice number 214 sh. 3,000
    8: Yassin invoice number 309 ksh. 2500
    20: Anwar invoice number 640 sh. 4300
    Luseno invoice number 400 ksh. 5400

17. The following balances were extracted from the books of Anyang"s wholesalers for the year ended 31 December 2010.

Sales	800,000
Purchases	420,000
Opening stock	90,000
Closing stock	50,000
Debtors	130,000
Creditors	90,000

Calculate

a) Margin (2mks)
b) Rate of stock turn over (2mks)

18. Highlight four reasons why consumers need to be protected. (4mks)
19. Outline four features of oligopoly market structures. (4mks)
20. Highlight three circumstances in which a cheque may be used to make payment. (3mks)
21. State four services offered by agents in banking sector. (4mks)
22. Lucy a newly employed teacher has joined Mwalimu SACCO in Meru outline four benefits to Lucy for being a member of the SACCO. (4mks)
23. Outline four measures a county may take to reduce imports. (4mks)
24. State four levels of inflation. (4mks)
25. Highlight four market gaps that give rise to a business opportunity. (4mks)

IMENTI CENTRAL
562/2
BUSINESS STUDIES
PAPER 2
JULY 2023

1. a) Explain five factors to be considered when designing an office. (10marks)
   b) Explain five uses of National Income statistics to an economy. (10marks)
2. a) Explain five features that differentiate a public company from a public corporation. (10marks)
   b) Outline five measures that can be used to curb inflation in Kenya. (10marks)
3. a) Explain five emerging issues of transport in kenya today. (10marks)
   b) Explain five ways in which commercial banks help in facilitating business activities in a country. (10marks)
4. a) Explain five characteristics of a successful entrepreneur. (10marks)
   b) Prepare a duly balanced three column cash book from the following information extracted from the books of Trendy Traders in the month of January 2016.
   Jan 1: Balance b/d. cash sh.4000. Bank sh.2700(cr)
   Jan 4: Settled Alweny creditors account of sh.8000 by cheque having deducted 6% cash discount.
   Jan 7: Bought goods on credit worth sh.5000 from Were traders.
   Jan 8: Received shs.6000 cash from Mutoma Traders
   Jan 16: Deposited shs.4 500 to the bank for private use.
   Jan 29: Received shs.19 950 from Kahawa by cheque after allowing 5% cash discount
   Jan 31: Banked all the cash leaving sh.1 500 in the office (10marks)

5. a) The East African Countries are moving towards an integrated economy. Explain five benefits that may accrue to the citizens due to this development. (10marks)
   b) Outline five measures that may be taken to solve unemployment in Kenya. (10marks)

6. a) The following balances were extracted from the books of Wema company limited as at 31st December 2012.

	Shs
Cash at hand	1 200
Cash at bank	11 000
Stock 1.1.2012	21 000
Office rent	1 700
Debtor	8 000
Bank loan	30 000
Creditors	10 000
Furnitures and fittings	7 500
Returns inwards	500
Stock 31.12.12	13 500
Sales	56 000
Purchases	20 500
Drawings	900
Capital	14 900
Salaries	4 000
Water and lighting	600
Postage	200
Motor van	35 000

   b) Prepare Wema ltd. Trading Profit and Loss A/C for the year ended 31st December 2012.
   c) Explain five factors to consider when choosing a means of communication. (10marks)

MURUKA KANDARA
BUSINESS STUDIES
FORM 4
Paper 1
JULY 2023

1. Outline **four** benefits that a business gain from its environment. (4mrks)
2. Highlight **four** limitation that small scale retailer operators face. (4mrks)
3. Give **four** factors that influence the location of a public warehouse. (4mrks)
4. Outline **four** ways in which inflation can be controlled by the government. (4mrks)
5. State **four** circumstances that would make the volume of stock change in a business. (4mrks)
6. Give **four** circumstances when a country may be forced to control her imports. (4mrks)
7. Highlight **four** uses of National Income statistics. (4mrks)
8. State **four** challenges that a business with no plan will encounter in its operations. (4mrks)
9. Highlight **four** merits of indirect tax in the Kenyan economy. (4mrks)
10. State **four** services that the central bank of Kenya offers to commercial banks. (4mrks)
11. Outline **four** strategies that can be used by small scale firms in order to expand. (4mrks)
12. Highlight any **four** contemporary trends of communication in Kenya today. (4mrks)
13. Highlight **four** reasons why the owner of a small business enterprise would prefer to a advertise his goods through internet. (4mrks)
14. Outline **four** roles played by Licensing as a government regulatory tool. (4mrks)
15. State **four** reasons why land is considered a prime factor of production. (4mrks)
16. State **four** benefits of replacing manual system with automatic one in carrying out office activities. (4mrks)
17. Outline **four** features of a general or property Insurance policy. (4mrks)
18. Outline **four** differences between the liners and tramps in sea transport.
19. Outline **four** measures being used by the government to control high rate of unemployment in Kenya. (4mrks)
20. For each of the following transactions indicates in the space provided the type of journal in which the record would be made. (4mrks)

Transaction	Journal
(i) Motor vehicle bought on credit	
(ii) Bought goods on credit	
(iii) Returned goods to credit suppliers	
(iv) Sold goods on credit	

21. The following balance were extracted from the books of Kiboko Traders on 31st January 2014.

	SHS.
Carriage outwards	1,800
Capital	10,000
Commission allowed	2,500
Drawing	1,500
Discount received	1,750
Furniture	8,200
Commission received	1,200
Creditors	1,050

Required: Prepare Trial balance as at 31 January 2014.

22. Outline **four** indicators of economic development. (4mrks)
23. The following information were extracted from books of Jumbo Traders on 31st December 2013.

	SHS.
General expenses	
Discount allowed	
Discount received	
Gross profit	
Salaries	
Rent payment	
Electricity	

Required: Repair a profit and Loss account for Jumbo Traders for the period ended 31st December 2013

24. The following transaction relate to the Masumbuko traders on 1st January 2014.
    (i) Started business with shs. 250,000 cash in Bank.
    (ii) Bought goods for shs. 200,000 from Otieno on credit. (4mrk)

26. Nyayo Traders had the following during the year 2013.

	SHS.
Capita 1- 1- 2013	420,000
Net profit	70,000
Drawing	130,000
Capital 31-12-2013	500,000

Required: Find the value of investment?

MURUKA KANDARA
565/2
BUSINESS STUDIES
FORM 4
Paper 2

1) a) Bidii Nyakio is a large-scale retailer shops in Nairobi, Machakos, Nyeri and Nakuru. Explain **Five** benefits of operating such shops. (10Marks)
b) Outline **Five** principles of taxation. (10 Marks)

2) a) Buildings in business centers are constructed in a way to display the goods on sale. Explain **Five** disadvantages of using that technique of sales-promotion. (10 Marks)
b) Explain **Five** factors that account for the existence of small firms. (10 Marks)

3 a) Explain **Five** factors that retard development in most developing nations? (10 Marks)
b) Explain **Five** types of unemployment in developing countries. (10 Marks)

4. a) Record the following transactions in Muema"s three column cashbook and balance it off as at 30th June 2012. (12 marks)

2012
June 2. KCB loan received by cheque Sh. 250,000
June 4. Cash sales amounting to Sh. 30,000.
June 6. Bought stock worth Sh. 70,000 and paid by cheque less 8% discount.
June 9. Received sh. 25,000 from Mr. Lonyangapuo a debtor by cheque after allowing 2% cash discount.
June 10. The proprietor took Sh.10,000 cash for his son"s birthday party.
June 12. Withdrew Sh.48,000 from the bank for office use.
June 15. Murgor settled his account of shs. 45,000 by cheque.
June 18. Paid wages Sh.10,000 Cash.
June 20. Murgor"s cheque was dishonoured.
June 27. Sold goods worth Sh. 68,000 receiving Sh.28,000 cash and the rest by cheque.
June 30. Transferred all cash to the bank Except Sh.8,000.

b) Explain **Four** ways through which the central bank control inflation. (8marks)

5 a) Explain **Five** Measures to safeguard the property of an organization (10 marks)
b) Explain **Five** Reasons that account for popularity of SACCOs in Kenya (10 marks)

6 a) The following Trial Balance was extracted from the books of Umoja General Merchants on 31 December 2013. (10 Marks)

Umoja General Merchants
Trial Balance as at 31 December 2013

	Dr.	Cr.
Motor vehicles	322,500	
Purchases	157,500	
Sales		337,500
Premises	412,500	
Drawings	7,500	
Capital		741,750
Bank		9,750
Cash	48,000	
Debtors	52,500	
Creditors		22,500
Stock	30,000	
Discounts	7,500	3,000
Returns	18,750	23,250
Salaries	75,000	
Power and Lighting	6,000	
	1,137,750	**1,137,750**

Stock as at 31 December 2013 was valued at Sh.16,500.
Required:
i) Prepare the Trading and Profit and Loss Account for the year ending 31 December 2013. (7 Marks)
ii) Balance Sheet as at 31 December 2013. (5 Marks)

b) Explain **Four** reasons why entrepreneurship is important to an economy. (8 Marks)

MURANG'A SOUTH A
565/1
2023
BUSINESS STUDIES.
PAPER 1
FORM 4

1. State four ways in which knowledge of business studies would benefit a secondary school leaver. (4mks)
2. Give four reasons why one would prefer a partnership instead of a sole proprietorship? (4mks)
3. Identify (by √) whether the following factors form the external or internal environment. (4mks)

Factors	External	Internal
a) Recruitment of workers		
b) Political stability		
c) Development of infrastructure		
d) Purchase of modern equipment		

4. State four characteristics of economic resources. (4mks)
5. Highlight four roles of warehousing in promotion of trade. (4mks)
6. Highlight four circumstances under which an insurance contract can be terminated. (4mks)
7. Outline four reasons why government of Kenya preferred to privatize state owned business enterprises. (4mks)
8. State the books of original entry in which each of the following transactions would be recorded.

Transactions	Book of original entry
a) Sold machine on credit	
b) Received sh 40,000 cash from Mutua a debtor.	
c) Sold goods worth sh 20,000 on credit to jirani stores.	
d) Returned goods previously bought to rajab traders.	

9. State four advantages of using m-pesa account to an individual. (4mks)
10. Outline four steps involved in personal selling. (4mks)
11. Highlight four challenges that may be encountered by using a long channel to distribute farm produce. (4mks)
12. State four business documents to which each of the following relates.

Statement	Document
(a) Informs the buyers when goods were dispatched.	
(b) A request by seller for payment in advance	
(c) Used to correct undercharge in an invoice	
(d) Show details of transaction between sellers and buyers.	

13. State four circumstances which a firm may choose to operate on small scale basis. (4mks)
14. The following information was extracted from the books of Juma stores on 31st march 2010

	Sh
Stock 1st april 2010	8000
Stock 31st march 2011	9000
Purchases	4500
Sales	21000

Calculate
i) Margin (2mks)
ii) Rate of stock turnover. (2mks)

15. Outline four causes of demand pull inflation. (4mks)
16. The following balances were extracted from books of Rapu merchants for the year ended 31st Dec 2006.

	Sh
Land	110,000
Debtors	64,000
Capital	166,100
Sales	95,000
Purchases	58,000
Stock	35,000
Creditors	47,700
General expenses	41,800

Prepare a trial balance as at 31st Dec 2016 (4mks)

17. Highlight four negative implication of rapidly growing population in a country (4mks)
18. Mention four circumstances under which a producer will find it necessary to transport goods by train. (4mks)
19. State four features of oligopoly market. (4mks)
20. In the spaces provided write decrease, increase or no effect to show the effects of each one of the following transactions on assets, liabilities or capital.

Transaction	Asset	liabilities	capital
(a) Bought furniture on credit (b) Paid creditors by cash (c) Withdrew goods for personal use (d) Converted personal van for business use.			

21. Give four reasons why a manufacturer may offer after sale services to his customers. (4mks)
22. Outline four features of capital as a factor of production. (4mks)
23. State four characteristics of direct production. (4mks)
24. Identify the office equipment that is used in each of the purposes. (4mks)
    (a) Printing postage impressions on envelope …….
    (b) Preparing cash receipts……
    (c) Cutting unwanted documents into tiny pieces……
    (d) Pinning papers together……
25. Give four circumstances under which a person could use signals to communicate with another. (4mks)

MURANG'A SOUTH A
565/2
BUSINESS STUDIES.
FORM 4
JULY 2023

1. a) State and explain FIVE services offered by wholesalers to retailers. (10marks)
b) Explain five advantages accruing to the country that have joined economic bloc (10marks)

2 **a)** Explain five barriers to effective communication (10marks)
b) Explain five monetary policies that Kenyan government uses to control supply of money in the economy. (10 mark)

3 **a)** Makini clinic has been experiencing difficulties in accessing clinics files. Explain five features of a good filing system (10 marks)
b) Demand for Subaru cars has been declining for the last two years. Explain five factors that could have caused this trend. (10marks)

4 a) Explain five ways in which an efficient road transport system may promote trade in a county. (10marks)
b) The following information relates to Jamu traders as at 31st Dec. 2009.

Opening stock	60,000
Purchases	161,000
Sales	208,000
Carriage lunkards	11,000
Salaries	22,000
Telephone charges	5,000
Water bills	2,100
Electricity charges	2,000
Insurance	1,000
Discount received	7,500
Additional information	
Telephone charges prepaid	1,100
Outstanding water bill	1300

Required
Prepare trading profit and loss A/C for the period ended 31st Dec. 2009 (10marks)

5 a) Unemployment has been used as campaign agenda in developing counties. Explain five causes of unemployment in these counties.
b) Explain five uses of national income statistics.

6 a) Explain five principles of insurance. (10marks)
b) On 1st February 2010, Juma traders had Ksh. 55,000 cash in hand and shs. 250,000 at bank. The following transactions took place during the month

Feb 2 Cash sales banked shs. 35260
Feb 3 Bought furniture in cash shs. 4,500
Feb 8 Paid Wafula, a creditor, shs. 94000 by cheque in full settlement of his account after deducting 6% cash discount.
Feb 12 Received a cheque for shs. 58800 from Wandia after allowing her a cash discount of shs. 1200.
Feb 15 Paid Salaries shs. 34000 in cash
Feb 20 Withdraw shs. 50,000 from bank for offices use.
Feb 23 Bought office equipment by cheque sh. 35,000
Feb 25 Anyango, a debtor, paid her account of shs. 75000 by cheque less 10% cash discount.
Feb 28 Deposited all cash into bank except shs. 13700

Required
Prepare a three column cash book and balance it off. (10marks)

MURANG'A SOUTH B
565/1
BUSINESS STUDIES.
PAPER 1
FORM 4

1. Identify the following categories of goods. (4mks)

Description	Class
(a) Goods that have no economic value	
(b) Goods that are intangible in nature	
(c) Goods that belong to the community or government.	
(d) Goods used as inputs to produce other goods.	

2. State four reasons for dishonouring a cheque. (4mks)
3. Mention four ways in which business ideas can be generated. (4mks)
4. Outline four difficulties faced by human being in satisfying their wants. (4mks)
5. Highlight four assumptions used in the circular flow of income. (4mks)
6. Give four differences between monopoly and oligopoly market structures. (4mks)
7. State four services that are rendered by the central bank to commercial banks. (4mks)
8. Classify each of the accounts indicated as either real, nominal or personal. (4mks)

Account	Classification
(a) Discounts received A/c (b) Kamau (a debtor) A/c (c) Premises A/c (d) Salary expense A/c	

9. Outline four advantages of warehousing to a retailer. (4mks)
10. State four benefits of "pooling of risks" to insurance company. (4mks)
11. Mention four consequences of a rapidly increasing population. (4mks)
12. Outline four features of a private company. (4mks)
13. Outline four benefits that may accrue to a business person who uses e-mail to communicate. (4mks)
14. For each of the following transactions in the table below, indicate in the spaces provided, the source document from which the transaction would be recorded. (4mks)

Transaction	Source document
(a) sale of goods on credit	
(b) Correction of an under charge in the invoice.	
(c) purchases on credit	
(d) Cash payments for goods.	

15. Outline four measures that Kenya government may put in place to reduce inflation in Kenya.(4mks)
16. The following information relates to Kenol traders as at 30th June 2016.

Premises	sh 400,000
Debtors	sh 160,000
Machinery	sh 200,000
Furniture	sh 100,000
Cash	sh 10,000
Bank overdraft	sh 100,000
Creditors	sh 40,000

Calculate capital for Kenol traders as at 30th June 2016.

17.

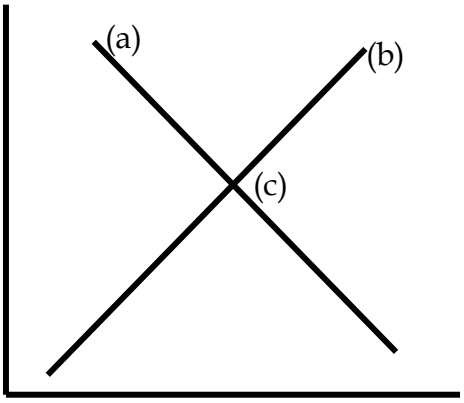

The following diagram represents demand and supply of a product. (5mks)

(a) Label the curves (a) and (b).
(b) State what is represented by point (c).
(c) On the diagram indicate equilibrium price (pe) and equilibrium quantity (qe).

18. List four complaints that may be received from consumers due to exploitation by traders. (4mks)
19. State four advantages of an open office layout to an organization. (4mks)
20. The following information relates to Mulango Traders for the period ended 30th June 2015.

Sales	sh 150,000
Opening stock	sh 25,000
Purchases	sh 130,000
Profit margin	sh 20%

Required:
Prepare a trading account for the year ended 30th June 2015.

21. Highlight four factors that may lead to the success of a business. (4mks)
22. State four circumstances under which a businessman would choose to transport goods by air. (4mks)
23. State four reasons why it may be necessary for Kenya to control imports. (4mks)
24. Highlight four factors that determine the size of a firm. (4mks)
25. State the level of production in each of the following activities. (4mks)

Activity	Level of production.
(a) cooking meals for students (b) harvesting maize (c) distribution of kerosene (d) boiling milk using electricity	

MURANG'A SOUTH B
565/2
BUSINESS STUDIES.
PAPER 1
FORM 2

1. a) Explain five functions of money (10mks)
   b) Differentiate between a public limited company and a partnership (10mks)
2. a) Explain five principles that guide the tax system in a country (10mks)
   b) Labour is one of the basic factors of production. Outline five measures that a business can take to increase the productivity of its labour force (10mks)
3. a) With the aid of a diagram, explain the effects of an increase in supply on equilibrium price and quantity of a commodity (10mks)
   b) Discuss five causes of unfavourable balance of payment for most developing countries (10mks)
4. a) Explain five factors that influence the choice of a channel for distributing flowers (10mks)
   b) Explain five circumstances that would influence a producer to use wholesalers in distributing farm produce (10mks)
5. a) The following balances relate to Msafiri traders as at 31st December 2014

	Sh
Purchases	900,000
Stock 1.1.2014	230,000
Buildings	1,200,000
Motor vehicles	750,000
Returns outwards	50,000
Debtors	190,000
Creditors	310,000
Loan from IDB	600,000
Cash	130,000
Bank	270,000
Drawings	100,000
Capital	1,840,000
Net profit	170,000

Additional information
i) Stock 31/12/14 280,000
ii) Expenses (including carriage inwards Shs. 150,000) 250,000

Required
a) Balance sheet as at 31st December 2014 (6mks)
b) Calculate
   i) Mark-up percentage (5mks)
   ii) Return on capital employed (2mks)
b) Explain five problems associated with a sole proprietorship form of a business (10mks)

6. a) Businesses are adopting new technology in their operations. Explain five limitations of adoption of this practice (10mks)
   b) The following balance sheet was extracted from the books of Sagana traders on 1st April 2015

Sagana Traders
Balance sheet
As at 1st April 2015

	Sh		Sh.
Equipment	200,000	Capital	415,000
Furniture	82,000	Mutai (creditor)	27,000
Stock	140,000		
Cash	20,000		
	442,000		442,000

he following transactions took place during the month of April 2015
4th April: Sagan traders sold her personal assets for sh. 30,000 receiving payment by cheque which she invested in the business
10th: She purchased goods for sh. 29, 000 on credit from Mutai
19th April: She returned goods worth sh. 3,000 to Mutai after they were found defective.

Required
a) Open the ledger accounts record the above transactions and balance them off.
b) Extract a trial balance (10mks)

MURANG'A SOUTH C
565/1
BUSINESS STUDIES.
PAPER 1

1. Identify with a tick (√), whether the following factors are either external or internal environment (4mks)

Factors	External	Internal
a. Recruitment of workers b. Political stability c. Development of infrastructure d. Purchase of modern equipments		

2. Give four reasons why a manufacturer may offer after sales services to his customers (4mks)
3. Highlight four factors that may lead to the success of a business (4mks)
4. State four circumstances under which a firm may choose to operate on small-scale basis (4mks)
5. List four complaints that may be received from customers who are exploited (4mks)
6. Outline four reasons why a properly drawn cheque may be dishonoured (4mks)
7. Highlight four challenges that may be encountered by using a long channel to distribute farm produce (4mks)
8. State four advantages of using M-pesa account to the account holder (4mks)
9. In the spaces provided, write decrease, increase or no effect to show the effect of each of the following transactions on assets, liabilities and capital (4mks)

Transaction	**Assets**	**Liability**	**Capital**
a. Bought furniture on credit			
b. Paid creditors by cheque			
c. Withdrew goods for personal use			
d. Converted personal van for business use			

10. State four reasons why it may be necessary for Kenya to control imports (4mks)
11. Highlight four assumptions applied in the circular flow of income (4mks)
12. Give four differences between monopoly and oligopoly market structure (4mks)
13. Outline four benefits that may accrue to a business person who uses e-mail to communicate (4mks)
14. Outline four reasons why government of Kenya preferred to privatize state owned business enterprises (4mks)
15. Identify the office equipment that is used in each of the following purpose (4mks)
    (a) Printing postage impression on envelope ……
    (b) Preparing cash receipts ……
    (c) Cutting unwanted documents into tiny pieces ……..
    (d) Pinning papers together ……..
16. State the books of original entry in which each of the following transactions would be recorded (4mks)

Transaction	**Book of original entry**
(a) Sold machine on credit	
(b) Received sh. 40,000 cash from Mutua, a debtor	
(c) Sold goods worth sh. 20,000 on credit to Jirani Stores	
(d) Returned goods previously bought to Rajab Traders	

17. Highlight four negative implication of rapidly growing population in a country (4mks)
18. The following information related to Muhongo Traders for the period ended 30th June 2015.

	Sh.
Sales	150,000
Opening stock	25,000
Purchases	130,000
Profit margin	20%

Required
Prepare a trading account for the year ended 30th June 2015 (4mks)

19. State four factors that decrease demand for a good (4mks)
20. Highlight four roles of warehousing in promotion of trade (4mks)
21. State four benefits of "pooling of risks" to the insurance company (4mks)
22. Outline four characteristics of economic resources (4mks)
23. Classify each of the accounts indicated as real, nominal or personal (4mks)

Account	Classification
(a) Discounts received a/c	
(b) Kamau (a debtor) a/c	
(c) Premises a/c	
(d) Salary expenses a/c	

24. State four characteristics of direct production (4mks)
25. Outline four measures that Kenya government may put in place to reduce inflation in Kenya (4mks)

MURANG'A SOUTH C
565/ 2
BUSINESS STUDIES.
PAPER 2

1 a) Jirani clinic has been having difficulties in tracing files for their clients. Explain five features of a good filing system (10marks)
b) Explain five monetary policies that Kenyan government uses to control the supply of money in the economy. (10 marks)

2 a) differentiate between a public limited company and a partnership (10 marks)
b) With the aid of a diagram explain the effects of an increase in supply on equilibrium price and quantity of a commodity. (10 marks)

3 a) Explain five principles of insurance (10 marks)
b) The following relate to Makuyu traders as at 31st Dec. 2014.

Purchase	900,000
Stock 1:1:2014	230,000
Buildings	1,200,000
Motor vehicles	750,000
Returns inwards	500,000
Debtors	190,000
Creditors	310,000
Loan from IDB	600,000
Cash	130,000
Bank	270,000
Drawings	100,000
Capital	1,840,000
Net profit	170,000

Additional information
i) Stock 31/12/2014 280,000
ii) Expenses (Including carriage inwards shs. 150,000) 250,000

Required
a) Balance sheet as at 31st Dec 2014 (6 marks)
b) Calculate
i) Mark up percentage (2 marks)
ii) Return on capital employed (2 marks)

4 a) Labour is one of the basic factors of production. Outline five measures that a business can take to increase the productivity of its labour force. (10 marks)
b) Explain five factors that influences the choice of a channel for distributing flowers (10marks)

5 a) Employment has been used as a campaign agenda in developing counties. Explain five causes of unemployment in these counties. (10 marks)
b) Discuss five causes of unfavorable balance of payment for most developing countries. (10marks)

6 a) Explain five ways in which an efficient road transport system may promote trade in a county.
b) The following balance sheet was extracted from the books of Sagana Traders on 1st April 2015

SAGANA TRADERS
BALANCE SHEET
AS AT 1ST APRIL 2015

	Sh		Sh
Equipment	200,000	Capital	415,000
Furniture	82,000	Mutai (Creditor)	27,000
Stock	140,000		
Cash	20,000		
Total	**440,000**		**442,000**

The following transactions took place during the month of April 2015.
4th April: Sagana traders sold her personal assets for shs 30,000 receiving payments bycheque which she invested in the business.
10th April: she purchased goods for shs. 29,000 on credit from Mutai
19th April: She returned goods worth shs 3,000 to Mutahi after they were found defective.

Required
a) Open the ledger accounts, record above transactions and balance them off.
b) Extract a trial balance as at 30th April 2015.

NYERI CENTRAL
565/1
BUSINESS STUDIES
2023
PAPER 1

1. State **four** benefits of specialization to a society. 4mks
2. Outline **four** contents of an insurance policy. 4mks
3. Highlight four reasons why politicians use bill boards as an advertising media. 4mks
4. State **four** factors that may limit a consumer"s satisfaction. 4mks
5. Outline **four** roles of an entrepreneur in production. 4mks
6. Highlight the circumstances under which a firm would decide to use electronic filing system. 4mks
7. Briefly explain the following terms:
   i) Equilibrium
   ii) Joint supply
   iii) Composite supply
   iv) Derived demand
8. There has been a general rise in prices of food stuff in Kenya. Give **four** effects of this trend. 4mks
9. Outline **four** demerits of an indirect tax. 4mks
10. State **four** monetary tools used by the central bank to control money in circulation in Kenya. 4mks
11. State **four** sources of capital to a Public Corporation. 4mks
12. State the unit of carriage for each of the following modes of transport. 4mks

Mode of transport	
Portage	
Sea	
Road	
Cartage	

13. State **four** factors to be considered in the choice of distribution channels. 4mks
14. Outline four sources of power for a monopolistic in an economy 4mks
15. Highlight **Five** ways in which a business idea can be implemented 5mks
16. The following balances were extracted from the books of Jikaze Traders as at 30th June 2016.

	Shs.
Cash	12,500
Cash at hand	7,500
Wages due	3,500
Creditor	11,500
Debtors	30,000
Loan from bank	60,000
Motor vehicles	100,000
Equipment and machinery	50,000
Stock	25,000

Prepare at balance sheet for Jikaze Traders as at 30th June 2016. 5mks

17. For each of the following transactions indicate the book of original entry in which it is recorded 4mks

Bought an office machine on credit	
Returned goods to the supplier	
Withdrew cash for personal use	
Sold goods on credit to Omondi	

18. The following information was extracted from the books of Mungai fashion house for the year ended 2013 Dec 31st. 4mks

Purchase	shs. 760,000
Closing stock	shs. 120,000
Stock	shs. 40,000
Mark up	25%
Sales	shs.800,000
Rent income	shs.20,000

Net profit was 5% total sales

Required: prepare a trading profit and loss account for the business.

19. The table below shows various documents used international trade. Bill of landing, letter of credit, indent proforma invoice, match the above documents with the relevant statement given in the table below.

Statement	Document
1.Used to order for imports	
2.Used by importer to obtain permission from central bank of goods will be made	
3. Assures the exporter that payment of goods will be made	
4.Proves ownership of good upon arrival at the port	

20. Outline the circumstance under which you would use the following postal services. 4mks

21. (a) Classify the following government expenditure as either recurrent, capital or transfer expenditure. 3mks

Expenditure	
Bursary to needy students	
Salaries to civil servants	
Construction of S.G.R.	

(b) Distinguish between the impact and incidence of tax. 1mks

22. Outline four problems encountered in development planning. 4mks

23. State **four** ways used by the government to promote trade in Kenya. 4mks

24. The average consumer price for a 500g container of fat for various years shown in the table below. 3mks

Year	Consumer Kshs	Consumer price index
2000	47	100
2001	53	
2002	62	
2003	74	

25. In the spaces provided indicate with an x whether each of the followed transaction will increase, decrease or have no effect in the balance sheets totals. 4mks

Transaction			
Buying stock in cash			
Depositing extra cash into business account			
Drawing cash for personal use			
Buying stock on credit			

NYERI CENTRAL
565/2
BUSINESS STUDIES
2023
PAPER 2

1. (a) Explain **five** ways in which filing of documents facilitates smooth running of an office. 10mks
   (b) Highlight **five** disadvantages of cartels to consumers. 10mks

2. (a) On 1st June 2010, Ngamire Traders had cash in hand shs.87,000 and cash at Bank sh.250,000. During the month, the following took place:
   June:2: Cash sales sh. 50,000 issued a receipt No.063.
   June:3: Paid salaries and wages shs.101,500 by cheque, no.083.
   June:6: Received a cheque for shs.76,800 form Kemunto, after allowing her a cash discount of 4% receipt no.064.
   June:12. Settled Omwambi"s account of shs.40,000 in cash having deducted sh. 800 cash discount Receipt No.0656.
   June:18: Withdrew shs.30,000 from bank for office use.
   June:21: Received shs.16,500 cash from Mwikali in settlement of his account less sh.600 cash discount. Receipt no.065.
   June:22: Bought office furniture by cheques sh.85,000 Receipt No. 734.
   June:23: Withdrew sh.5000 cash for private use.
   June:28: Paid wages sh.24,000 in cash receipt No.801.
   June:30: Received a cheque for shs.150,000 in respect to cash sales. Receipt no.066.

   Required:
   (i) A cash receipt journal. 5mks
   (ii) A cash payment journal. 5mks

   (b) The table below represents the supply of maize flour for 3 months.

Year 2016	Price per kg	Quantity supplied in (kgs)
January	120	150,000
February	120	80,000
March	120	50,000

   Explain five reasons to account for the change in quantity supplied. 10mks

3 (a) Explain five circumstances under which oligopoly market structure may arise. 10mks
   (b) Advice the cabinet secretary for trade and industry why Kenya should be a member of the East African Community E.A.C. 10mks
4 (a) Explain five uses of National income statistics. 10mks
   (b) Explain five circumstances under which a credit note can be issued. 10mks
5 (a) Discuss five insurance policies a person take to cover employee related risks. 10mks
   (b) Explain five ways through which the central bank control inflation. 10mks
6. (a) Explain five ways that the government as an external environment factor can influence Business Activities. 10mks

   (b) The following information relates to Ingo Traders as at 31 December 2006.

	Sh.
Purchases	400,000
Stock 1-1-2016	150,000
Stock 31-12-2006	50,000
Mark up	25%
Expenses	40% of Gross profit

   Calculate:
   i) Turn over 4mks
   ii) Net Profit 3mks
   iii) Rate of stock turnover 3mks

KANGEMA MATHIOYA
565/2
BUSINESS STUDIES
Paper 2
July/August 2023
Time 2½ hours

Answer any **FIVE** questions.

1. a) Explain **five** emerging issues in office management. (10 marks)
b) Explain **five** reasons why countries prepare development plans. (10 marks)

2. a) Discuss **five** circumstances under which an insurance contract may be terminated. (10 marks)
b) Highlight five problems likely to be faced by consumers when a firm operates as a monopoly. (10 marks)

3. a) Mathioya Enterprises started business with sh 800,000 in cash on 1st June 2011.

June 2011 :2 Deposited sh 450,000 cash into the bank
:8 Purchased goods for resale sh 40,000 in cash
:11 Took sh 20,000 in cash for personal use.
:19 Paid salaries shs 120,000 by cheque.
:25 Cash sale 85,000
:30 Paid salaries shs 80,000 by cheque.

Required:
i) Enter the above transactions in Mathioya Enterprises ledger accounts.
ii) Balance the ledge accounts and extract a trial balance as at 30th June 2011. (12 marks)
b) Explain four measures put in place by the Transport Licensing Board (TLB) to curb road Carnage in Kenya. (8 marks)

4. a) Kenya, a member of East African community, has been experiencing deteriorating terms of trade. Explain five factors that could have contributed to this trend. (10 marks)
b) Most governments continue operating public corporations in their countries despite their dismal performance. Explain **five** reasons why this is so. (10 marks)

5. a) Discuss **five** measures the government can undertake to promote entrepreneurship practices in Kenya. (10 marks)
b) Explain with the aid of a well labelled diagram the effects of setting price above the equilibrium price. (10 marks)

6. a) Explain **five** principles of public expenditure. (10 marks)

b) The following balances were extracted from the books of accounts of Kangema Enterprises as at 31st December 2010.

	Shs
Stock (31st December 2010)	294,600
Carriage outwards	20,000
Carriage inwards	31,000
Return outwards	32,200
Purchases	1,187,000
Sales	1,851,000
Discounts received	19,000
Salaries and wages	362,800
Discounts allowed	30,400
Insurance	36,800
Stock (1st January 2010)	236,000

Required
Prepare the trading, profit and loss account for the year ended 31st December 2010. (10 marks)

KASSU
JUNE EXAMINATIONS
2023
BUSINESS STUDIES
PAPER 1

1. Outline four aspects of demographic environment that influences the operations of business. (4 marks)
2. Highlight four unethical practices that business may get involved in. (4 marks)
3. Highlight four merits that will accrue to a business by adopting the internet as a means of communication (4marks)
4. State four conditions necessary for successful development planning to take place in a country. (4 marks)
5. Outline four channels of distribution for exported Agricultural products. (4 marks)
6. Highlight four ways in which an efficient transport system can enhance trade. (4 marks)
7. State whether the following business transactions increases, decreases or has no effect on the assets, liabilities or capital. (4 marks)

Transaction	Assets	Liabilities	Capital
a) Bought furniture on credit			
b) Paid creditors by cash			
c) Investment by the owner			
d) Purchase stock by cheque			

8. Highlight four features of oligopoly market structures. (4marks)
9. The following transactions relate to Mutinda traders for the month of January 2008.
   January 8 purchased goods on credit from Furaha traders worth sh.12000
   12 Sold goods to Jane traders worth sh.20000
   Record the transactions in the ledger accounts given below. (4 marks)
10. The statements below contains descriptions relating to some type of warehouse. In the space provided, state the type of warehouse to which each description refer to. (4 marks)
    Description Type
    a) Used to store exports and imports……
    b). Anybody can rent spaces in it for storing goods temporary……
    c) Operated for owners exclusive use ……
    d) Owned and operated by farmers and manufacturers……
11. Highlight four functions of Non-banking financial institutions. (4 marks)
12. State four reasons why consumers must make a choice when satisfying competing wants. (4 marks)
13. Outline four assumptions used to explain the circular flow of income in a two sector economy. (4 marks)
14. State four characteristics of subsistence production in Kenya. (4marks)
15. The following table shows the price of 2kg of maize flour 1 loaf of bread, and 1 packet of milk in 2013 and 2014 with their weights. (4 marks)

Items	Prices 2013	Prices 2014	Weights
Flour	80	85	2
Bread	50	60	1
Milk	40	60	3

Required:
Calculate Consumer Price Index (C.P.I) for the year 2014 for the basket of goods composed of the three items using the Weighted Average Method and determine rate of inflation

16. State four disciplines in Business studies. (4marks)
17. Name the document that matches the following descriptions. (4 marks)

	Description	Document
(a)	Prepared by an exporter giving details about the country where goods are imported from	
(b)	Shows prices charged as certified by the importing country"s officials	
(c)	An order sent by an importer to an agent in the exporting country	
(d)	Enables the importer to initiate clearing of customs duty early enough to avoid delays.	

18. Highlight four features of a mail order stores in home trade. (4 marks)
19.

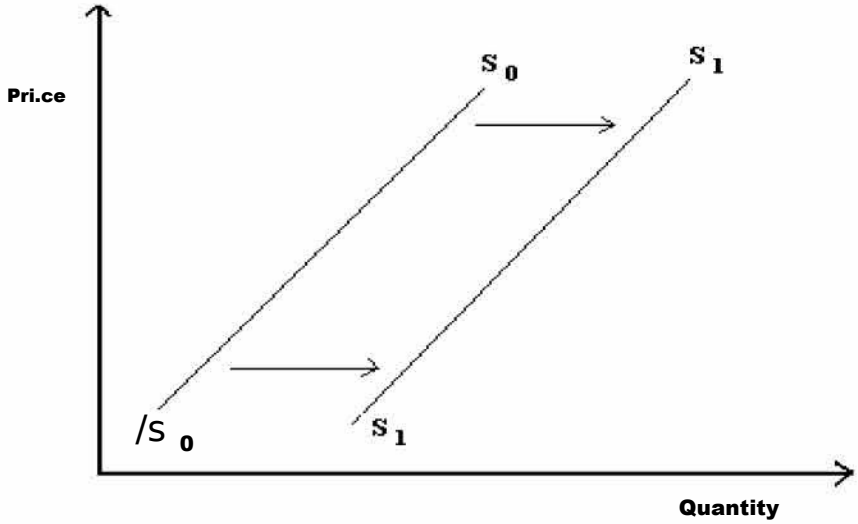

The diagram below shows a shift in the supply curve of a given commodity. (4 marks)

State four reasons for the shift in the supply curve. (4 marks)

20. Identify the types of unemployment described below. (4 marks)
    a) ..... .is a type of unemployment that occurs when demand for labor declines due to either change in the method of production or decrease in supply of goods and serv
    b) ..... is a type of unemployment which occurs when workers full capabilities are not fully utilized.
    c) ..... is a type of unemployment which occurs to those employed on contract basis
    d) ..... occurs when a country goes through economic activities alternating f boom to recession

21. Highlight four circumstances under which an insurance contract may be terminated. (4 marks)
22. State four negative effects of an ageing population. (4 marks)
23. State four importance of balance sheet. (4marks)
24. Outline four reasons as to why a cheque is returned to the payee while indicated "refer back to the drawer." (4 marks)
25. The following balances were extracted from Mwangaza traders' books of accounts.

	Shs.
Opening stock	25,000
Closing stock	35,000
Purchases	190,000
Mark- up	20%

Calculate:
    a) Cost of sales (I mark)
    b) Gross profit (I mark)
    c) Sales (I mark)
    d) Rate of stock turnover(ROSTO) (I mark)

KASSU
JUNE EXAMINATIONS
2023
BUSINESS STUDIES
PAPER 2

1. a) Explain **five** benefits enjoyed by a business that operates with a business plan (10 Marks)
   b) Describe **five** types of advertising techniques used in product promotion. (10 Marks)
2. a) Explain **five** advantages of trade liberalization. (10 Marks)
   b) Explain **five** internal diseconomies of scale to a firm as a result of expansion. (10 Marks)
3. a) Explain **five** Benefits of an enclosed office plan. (10 Marks)
   b) On 1st July, 2016 Ekalale Traders had cash in hand sh. 85,200 and cash at bank sh.40,000 (Cr). During the month, the following transactions took place:

July

2	cash sales sh. 42,630 was paid directly into the bank
5	Received a cheque of sh. 14,100 from Ruth in full settlement of her account.
9	Bought goods worth sh. 26,240 cash.
12.	Cash sales sh. 42,950 payment received by cheque
15	Paid Ndoigo"s account of sh. 25,000 in cash less 5% cash discount.
17.	Paid wages sh. 24,000 in cash
18	Withdrew sh. 16,000 from bank for office use.
20	Bought stationery sh.850 cash
22	Cheque received from Ruth was dishonoured.
28	Received a cheque of sh. 9,500 from Kemamo after he deducted a 5% cash discount
31	All cash was banked except sh.10,000.

Required:
Prepare a three column cash book duly balanced. (10 Marks)

4. a) With the aid of a suitable diagram, explain the effects of a decrease in supply on the equilibrium price and quantity of a product (10 Marks)
   b) Describe **five** government initiated methods that help in the protection of consumers from exploitation by dishonest traders (10 Marks)
5. a) Outline **five** differences between a partnership form of business organisation and a public limited company. (10 Marks)
   b) Explain **five** causes of cost-push inflation (10 Marks)
6. a) Explain **five** demerits of direct taxation (10 Marks)
   b) Masaku Investments operates a wholesale business. The following transactions took place in the month of May 2016

May	3	Sold goods on credit to Kyalo sh. 60,000
"	8	Purchased goods on Credit from Musau Stores sh. 120,000
"	12	Returned goods to Musau Stores worth sh. 6,000
"	16	Purchased goods on Credit from Musau Stores 160,000
"	22	Sold goods on Credit to Musyoki Retailers sh. 150,000
"	23	Bought a new Motor Van from Mashariki Motors worth shs. 3,200,000
"	24	Kyalo returned goods worth sh. 10,000.
"	29	Sold equipment worth sh. 840,000 on credit to Chap Chap Limited.

Required:
Record the above transaction in the relevant books of original entry for Masaku Investments. (10 Marks)

MOKASA
565/1
BUSINESS STUDIES
2023
2 Hours

1. State four visual means you would use when communicating with a friend. (4 marks)
2. Distinguish the following types of goods, citing examples in each case. (4 marks)
   i) Intermediate and finished goods
   ii) Material and No material goods
3. Outline four micro-economic factors that promote business operations. (4 marks)
4. Highlight four benefits to a member of a savings and credit cooperative society. (4 marks)
5. Clearly state the difference between the following product markets. (4 marks)
6. Highlight four reasons that account for the popularity of air transport in Kenya among the passengers. (4 marks)
7. State four features of a developed country. (4 marks)
8. Outline four measures that Kenyan Government may use to curb the high rate of unemployment among its youthful population. (4 marks)
9. Fill in the missing figures in the table below. (4 marks)

ASSETS	LIABILITEIS	CAPITAL
14,000	15000	(a)
(b)	1800	5700
24,000	(c)	18,000
123,000	76,000	(d)

10. Highlight four limitations that may accrue to a producer who uses intermediaries in the distribution of her products. (4 marks)
11. The use of electronic billboards in product promotion has gained a lot of popularity in the recent past. Give four advantages of using electronic billboards. (4 marks)
12. Highlight four uses of a journal proper. (4 marks)
13. Highlight four reasons for co-insurance. (4 marks)
14. In the spaces provided below, state the characteristics of an entrepreneur to which each of the statements relate. (4 marks)
    - They don"t give up easily eve when the going if tough ……
    - Ability to watch the trends and tell what people need in future
    - They ensure that customers area satisfied so as to continue buying from the business
    - Putting money into new business whose profits are not assured
15. On 1st Jan 2023, lyon opened a stationery shop with shs 65000. During the month, she invested and additional shs 12000 and withdrew shs 23400 for personal use. On 28th Feb 2023, the final capital was shs 40,000. Calculate the profit or loss made in the course of that trading period. (4 marks)
16. List four types of economic integration (4 marks)
17. From the following transactions, include the effects (Increase, Decrease or No effect) on assets, Liabilities and capital of a Business. (4 marks)

	Transactions	Capital	Assets	Liabilities
a)	The owner took goods worth sh 4,000 from the business for family use			
b)	Paid electricity expense sh 2,000 by cheque			
c)	Sold goods worth sh 5,000 for shs 4,700 on credit			
d)	Received a commission from a creditor shs 3,000 cash			

18. Outline four contents of an invoice. (4 marks)
19. State four ways in which the government can influence the price of a commodity. (4 marks)
20. Outline four requirements for opening a current account with a commercial bank. (4 marks)
21. Highlight four strategies that a small firm could adopt to expand so as to enjoy economies of scale. (4 marks)
22. Other than taxation, outline four other sources of internal public finance. (4 marks)
23. Give four benefits of a retailer establishing own business. (4 marks)
24. Highlight four levels of inflation. (4 marks)

25. The following balances were extracted from the books of Mzee pembe for the period ended 31st December 2015.

Carriage on sales	3,000
Salaries	6,000
Rent income	8,000
Interest on loans	4,000
Gross profit	5,000
Insurance	14,000
Commission received	3,000

Prepare a profit and loss account as at 31st December, 2015.

MOKASA
565/2
BUSINESS STUDIES
2023
Paper 2

1. a) Explain five advantages of division of labour. (10 marks)
   b) Explain five problems in calculating income using the output approach (10 marks)
2. a) Describe five means of written communication (10 marks)
   b) Outline five ways a country may control her imports so as to correct her Balance of payment disequilibrium. (10 marks)
3. a) Explain four measures that can be taken to control demand pull inflation (8 marks)
   b) Kivunja started business o ist January 2023 with capital Sh 120,000 in cash.
   The following transactions took place during the first week of the month:
   2023
   Jan 2: Opened a bank account and deposited cash Sh 90,000
   3: Bought stock of goods for Sh 40,000and paid Sh20,000 cash, the balance to be paid later.
   4: Cash sales paid direct into the bank sh 12,000
   5: Paid rent Sh 2,000 in cash
   5: Sold goods Sh 21,000 payment received by cheque.
   6: Bought office equipment"s for Sh 150,000 by cheque.
   7: Received a commission from Taptok traders sh 3,000 cash
   Required
   Prepare the relevant accounts, balance them off on 7th January 2023 and extract a trial balance as at that date. (12 marks)
4. a) Explain five insurance policies you would advise your Principal to take as she/he insures your school resources (10 marks)
   b) Using a diagram, explain the effect on the decrease in supply on equilibrium price and quantity while demand is constant (10 marks)
5. a) Explain five problems associated with youthful population (10 marks)
   b) Explain five roles of central bank in an economy (10 marks)
6. a) Explain four services that are offered by retailers to consumers. (8 marks)

   b) The following trial balance relates to Belion traders for the period ended 31st December 2016.

Belion traders
Trial Balance
As at 31/12/16

Items	Dr(Sh)	Cr(Sh)
Gross profit		800,000
Buildings	1,800,000	
Debtors	400,000	
Creditors		375,000
Stock	650,000	
Bank	250,000	
Cash	80,000	
General expenses	240,000	
Discount allowed	21,000	
Discount received		30,000
Commission received		15,000
Furniture	480,000	
Capital		2,701,000
	3,921,000	3,921,000

Additional information
i). Stock on 1st January 2016 was valued at Shs. 580,000
ii). Profit margin was 20%

Required.
Trading profit and loss account for the period ended 31st December 2016 and a balance sheet as at that date. (12 marks)