ALL SUBJECTS

THE KENYA PRIMARY SCHOOLS EDUCATION ASSESMENT

KPSEA 2023 EXAMINER FINAL REVEAL

A KPSEA 2023 PREDICTION WITH PRECISION

This PDF Comprises prediction questions for each subject prepared by a panel of top KNEC writers. All the KPSEA 2023 Candidates are advised to take the prediction questions therein seriously!

For Marking Schemes Contact

0724333200/ 0795491185

Mr Machuki

Confidential!!!

Kenya Educators Consultancy Wishes all the KPSEA 2023 Candidates the best of Luck ahead of the KPSEA National Exams.

©2023 The Kenya National Examinations Council

KPSEA 2023 FINAL REVEAL SERIES

PRE-KPSEA NOVEMBER 2023 EXAMS

ENGLISH

Time: 1 Hour 40 Minutes

SUCCESS TO ALL KPSEA 2023 CANDIDATES!!

Read the following dialogue and answer questions 1 - 5.

Norah : Good evening, mother. How was your day?

Mother : Good evening my daughter. You sound overjoyed.

Noran : Where are you?

Mother : I am in the kitchen preparing dinner.

Norah : I have good news for you. Today my painting won a prize. In fact I got the first prize.

Mother : That's great. I am glad to hear that. You have been practising your skill everyday. Your hard work has paid.

Norah : Thank you mother. But I would not have made it without your support.

Mother : You are welcome dear. I will bake a cake so that we can celebrate.

Norah : Oh, thank you mum. You are the best.

1. How did Norah's mother notice her daughter was different that day?
   A. She was home earlier than usual.
   B. She sounded delighted.
   C. She was talking too much.
   D. She greeted her mother loudly.
2. The good news was
   A. Norah was overjoyed that evening.

B. Norah's performance had improved.
C. Norah's piece of work had won a prize.
D. Norah had been paid for hard work.

3. Which one of the following did not contribute to Norah's success?
   A. Her Creative Arts teacher.
   B. Her supportive mother.
   C. Her hard work
   D. Her determination
4. The English saying that describes Norah best is _____
   A. a bad work man blames his tools
   B. the early bird catches the worm
   C. all's well that ends well
   D. practice makes perfect
5. To appreciate her daughter's achievement, Norah's mother
   A. prepared a special dinner
   B. praised her hard work
   C. promised to bake her a cake
   D. promised to support her talent

Read the following passage and answer questions 6-10.

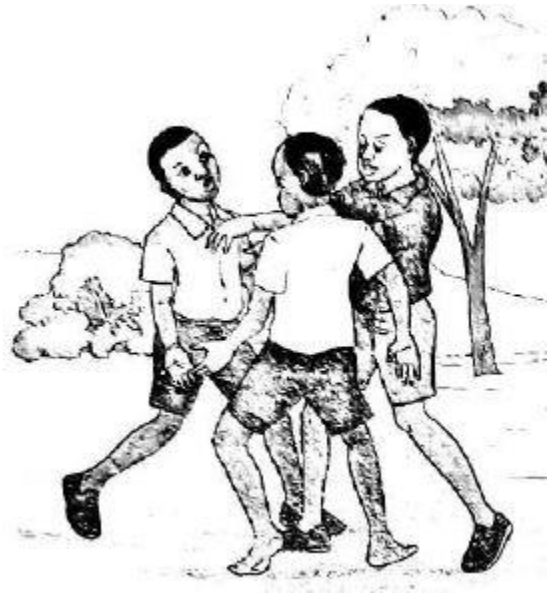

It was a few minutes past noon. The two herds- boys met at the watering point. Ebul and Otul were long time enemies. They always argued who was to water first his animals. I stood aside and watched the two burn with anger. Ebul clenched his fists as Otul walked angrily towards him.

Ebul, the stronger of the two, wrestled Otul while landing painful slaps across his face. He fell to the ground and was struggling in vain to gain his balance. Otul was overpowered but did not give up. He was throwing his legs aimlessly. By mere luck, he landed a huge kick in Ebul's stomach. The two boys now lay on the ground and none of them made any attempt to attack the other. All their energy was drained.

The fight was finally over but the enmity still continued. Otul sustained a swollen nose while Ebul held on his stomach.

6. From the story, we can say the enmity between Ebul and Otul was because of
   A. stupidity
   B. satisfaction
   C. ignorance
   D. selfishness
7. When Ebul clenched his fists, he wanted to throw
   A. an insult
   B. a kick
   C. a punch
   D. a slap
8. Which one of the following is not **true** according to the passage?
   A. Otul was not as strong as Ebul.
   B. Otul gave up when he was overpowered.
   C. Throwing of legs carelessly saved Otul.
   D. The fight between the two did not have a winner.
9. Choose the best title for the story you have read.
   A. Ebul and Otul settle their differences.
   B. Ebul and Otul fight over resources.
   C. Ebul and Otul compete in wrestling.
   D. Ebul and Otul stop being enemies.

Read the following passage and answer questions 10 - 12.

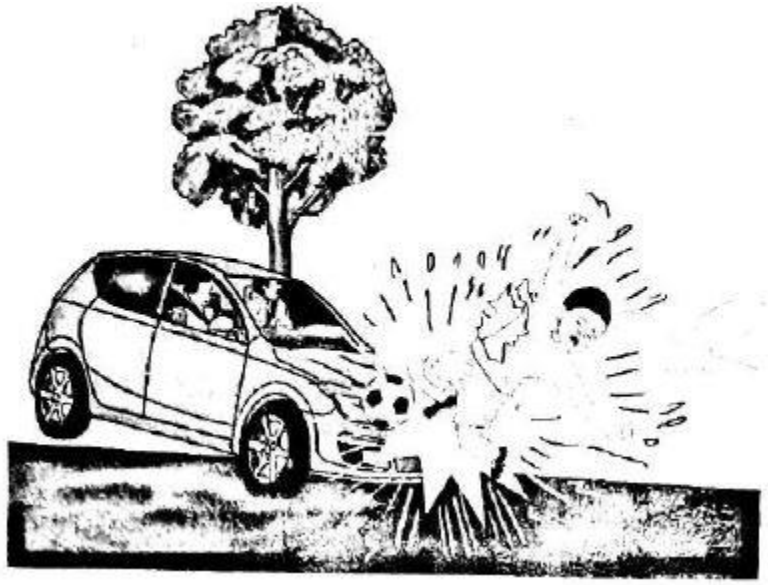

Road accidents have become common and frequent on our roads. They have caused injuries as well as deaths. Failure to observe and follow road traffic rules is the main cause of some of these tragic accidents.

Speeding, drunk driving and ignorance from motorists are problems that need to be solved. To reduce the number of accidents, we should follow all the traffic rules and regulations.

Another habit that has worsened the situation is the use of mobile phones while driving. This distracts the driver and it is quite risky. On the other hand, pedestrians should be well informed. They should make proper use of side walks, footbridges and zebra crossings.

10. Why are road accidents common on our roads?
    A. Motorists do not follow traffic rules.
    B. Most vehicles are in poor conditions.
    C. Our roads are narrow and vehicles are too many.
    D. Many drivers drive while drunk.
11. How has modern technology contributed to frequent road accidents?
    A. Drivers do not read the road signs.
    B. Drivers use mobile phones while driving.
    C. Drivers take alcohol while driving.
    D. Drivers exceed the speed limit.
12. It is not safe, according to the passage, for a pedestrian to use
    A. a zebra crossing
    B. a side walk
    C. a footbridge
    D. a round about

Read the following passage and answer questions 13 - 15.

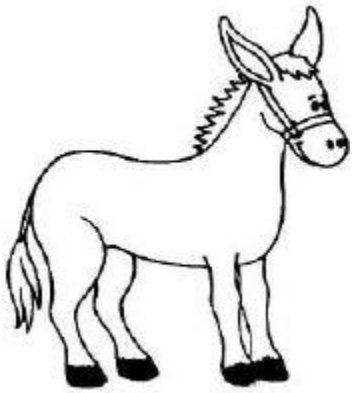

There was a man who owned a donkey and a goat. He used the donkey to carry loads of items from the village to the city where he would hawk around selling. Sometimes, he would lend the donkey to others on hire when he was not using it. The donkey worked tirelessly every day, so the man used to feed it more food than the goat.

Full of jealousy, goat advised the donkey one day, "You work every day, seven days a week without any rest. You need to pretend
you are sick. By doing so, you will be allowed to rest for a few days."

The donkey agreed and the plan worked. However, the man went to consult a doctor about the donkey's strange illness. The doctor gave a solution. To cure the donkey, the man needed to feed it with the goat's liver. The man killed the goat and fed its liver to the donkey. The goat lost its life by planning evil against the donkey.

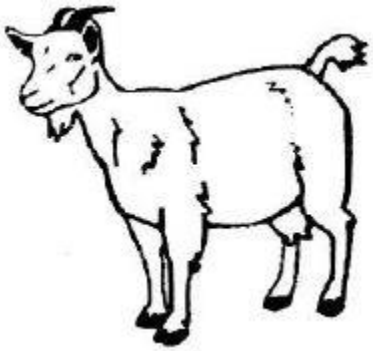

13. Why did the man treat the donkey better than the goat?
    A. The goat would be killed for meat.
    B. The donkey did most of the man's work.
    C. The goat was cheaper than the donkey.
    D. The donkey was borrowed daily by the villagers.

14. From the passage, the words **"the plan worked"** have been used to mean
    A. the donkey became sick.
    B. the donkey pretended to be sick.
    C. the donkey was allowed to rest.
    D. the donkey was taken to a doctor.
15. What important lesson can be learnt from the story?
    A. Jealousy can turn against you.
    B. A friend's advice is always right.
    C. Pretending to be sick is dangerous.
    D. A friend's liver can cure a strange illness.

Fill in the blank spaces 16 - 20 using the most appropriate word from the choices given.

Mountain __16___ has been done by many people from ancient times. This activity helps one to __17__ fear. It also makes one mentally and physically ___18___ However, you need a lot of _19___ because there is always the risk of slipping and ___20__ off.

	A	B	C	D
16	walking	climbing	sailing	sliding
17	overcome	increase	produce	understand
18	awake	big	healed	fit
19	strength	courage	energy	advice
20	fall	fell	falling	failing

For questions 21 to 25, fill in the blank spaces with the most suitable alternative from the choices given.

21. All the table clothes were neatly by the house girl.
    A. lain
    B. lied
    C. lay
    D. laid
22. _____ Mulei is very tall, he cannot play basketball.
    A. Because
    B. Incase
    C. Although
    D. Unless
23. The route we used was than the other one.
    A. short
    B. shorter

C. shortest
D. shortly

24. Not everyone understood all the speaker said.
    A. That
    B. which
    C. when
    D. what
25. With a bow and an arrow the hunter aimed the antelope.
    A. to
    B. for
    C. on
    D. at

For questions 26-30, complete each sentence with the least alternative from the choices given.

26. Bernad bought a new bicycle,
    A. doesn't he
    B. didn't he
    C. does he
    D. did he
27. Grandmother us an interesting story about monsters.
    A. told
    B. gave
    C. said
    D. delivered
28. The thief escaped quietly the open window.
    A. into
    B. inside
    C. through
    D. across
29. They lived
    A. peaceful
    B. peacefully
    C. harmonious
    D. harmony
30. The most awaited match ____ off at three forty-five.
    A. put
    B. set
    C. took
    D. kicked

KPSEA 2023 FINAL REVEAL SERIES

PRE-KPSEA NOVEMBER 2023 EXAMS

ENGLISH COMPOSITION

Time: 40 Minutes

SUCCESS TO ALL KPSEA 2023 CANDIDATES!!

Use the correct format to write a seven-day diary touching on personal events about school activities.

Contact 0724333200/0795491185 for marking schemes or order online at
www.kenyaeducators.co.ke

Contact 0724333200/0795491185 for marking schemes or order online at
www.kenyaeducators.co.ke

KPSEA 2023 FINAL REVEAL SERIES

PRE-KPSEA NOVEMBER 2023 EXAMS

INTEGRATED SCIENCE

Time: 2 Hours

SUCCESS TO ALL KPSEA 2023 CANDIDATES!!

SCIENCE AND TECHNOLOGY

1. Two grade six boy visisted a cliff near their school and started shouting. After sometime, they were able to hear their sound back. What were the two boys most likely investigating?
   A. How far the sound travels .
   B. Reflection of sound.
   C. Direction of sound.
   D. How deep sound goes from a cliff.
2.

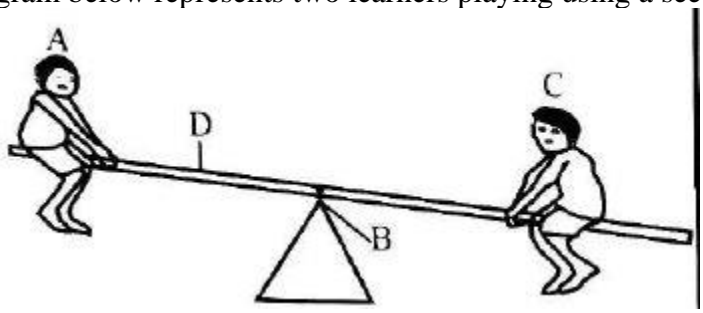

The diagram below represents two learners playing using a see saw.

   Among the following, which part represents the fulcrum?
   A. b
   B. D
   C. A
   D. C
3. During a class discussion, grade five leraner were asked to group vertebrates correctly into their groups. Among the following, which one of the vertebrates is the **odd** one out?
   A. Shark
   B. Spiny ant-eater
   C. Whale
   D. Dolphin

4. The following are signs and symptoms of a certain type of disease as listed by a grade five learner.
   i. Prolonged coughs
   ii. Chest pain
   iii. Loss of appetite
   iv. Night sweats

   Which one of the following diseases is described above?
   A. Influenza
   B. Pneumonia
   C. Asthma
   D. Tuberculosis

The human heart has different parts with different functions. Which among the part wll receive the oxygenated blood?

A. Right ventricle
B. Right uricle
C. Left auricle
D. Left ventricle

During a Science and Technology lesson, grade six learner were discussing about the blood components. Whicha among the following blood is necessary in transporting salts around the body?

A. Plasma
B. Platelets
C. White blood cells
D. Red blood cells

Kaimenyi was involved in a road accident and was rushed to a nearby hospital. On arrival, the doctor noticed he needed more blood. Who among the following was able to donate blood to him if he was in blood group B.

A. Kamau - Blood A
B. Vincent - Blood group AB
C. Fiona - Broup A and B
D. Kerubo - Blood group O

A grade six Science and Technology teacher displayed flash cards showing the safety precautions to be observed when handling computing devices. Which of the flashcards is not

correct?

A. Cover the desktop computers after use.

B. Sit too close to computer to avoid accidents.

C. Sit in a correct posture while using computers.

D. Do not eat or drink while using computers.

Three of the following are importance of the invertebrates in our environments. Which among the following is **not** a function?

A. Help in pollination.
B. Aerate soil making it suitable for farming.
C. Make food for birds and other animals.
D. Eat pests that destroy crops.

The following are parts of the female reproductive system. Which among the parts will provide room for the development of the embryo?

A. Uterus
B. Cervix
C. Vagina
D. Oviduct

Grade six Science and Technology teacher asked learners to go and find out from their communities ways of conserving water. Which among the following is **not** a correct way of conserving water in the community?

A. Building dams to trap rainwater.
B. Turning off water taps after use.
C. Re-using.
D. Sprinking clean water on dusty compound.

Three of the following are uses of acids in our daily lives. Which one of the following is **not** use of an acid?

A. Killing germs in food in our stomach.
B. Used to manufacture car batteries.
C. Used to manufacture bleaches.
D. Used in making fertilizers.

Grade six learners were discussing about different functions of different parts of a plant. Which among the following is **not** a function of the stem in green plants?

A. Manufacture food.
B. Stores food.
C. Provides support for the plant.
D. Transports water and mineral salts to other parts.

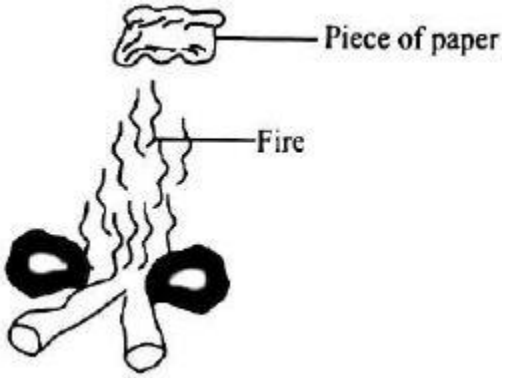

The diagram below demonstrates a certain method of heat transfer.

Which method of heat transfer was demonstrated above?

A. Radiation
B. Convection
C. Reflection
D. Conduction

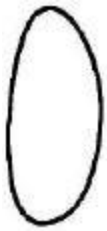

Below a diagram representing a phase of the moon.

Which among the following is the phase represented?

A. Quarter moon
B. Crescent
C. New moon
D. Gibbous

AGRICULTURE

16. Three of the following are routine practices in rearing of small domestic animals. Which among them is **not**?
    A. Feeding
    B. Shaving
    C. Cleaning tools and equipment.
    D. Maintaining appropriate number.
17. Different creeping crops takes different periods of time to mature. After how long will thorn melon mature and be ready for harvesting?
    A. 75 days
    B. 3 to 4 weeks
    C. 4 to 6 weeks
    D. 3 to 4 months
18. During a dry season, grade five learners visited a farmer near their school to learn about different types of crops. The learners were able to notice dry leaves were spread around the crops. Which among the following is the main reason for the practice?
    A. Conserving water.
    B. Supplying more nutrients to the
    C. Making soil to be more fertile. crops.
    D. Improving air circulation in the soil.
19. Mr. Nzioka is a well known farmer in his community. He grows different creeping crops in the farm. Which among the following is not a creeping crop in Nzioka's farm?
    A. Watermelon
    B. Pumpkin
    C. Strawberries
    D. Kiwi
20. Three of the following are practices carried out in caring for the creeping crop garden. Which among them is **not**?
    A. Weeding
    B. Thinning
    C. Applying manure
    D. Training creeping crops
21. A farmer used a thorn fence to fence around his maize farm. Which among the following animals would the maize farm be protected against
    A. Monkeys
    B. Moles
    C. Birds
    D. Gazelles
22. Musyoka is a very talented athlete with a good character. Which one of the following is not an importance of having a good character for a sports person?
    A. It boosts the self-confidence of the sports person.
    B. It allows the sports person have a negative attitude.
    C. It allows achieving of goal
    D. It allows teamwork amongst sports people.

Contact 0724333200/0795491185 for marking schemes or order online at www.kenyaeducators.co.ke

23. Grade five learners were asked to state the types of vegetables that can best be planted using innovative gardening. Which among the following **cannot** be grown in a vertical innovative gardening?
    A. Spinach
    B. Coriander
    C. Maize
    D. Kales
24. Which among the following can **best** be used in controlling sheet erosion?
    A. Building gabions
    B. Growing cover crops
    C. Contour ploughing
    D. Constructing terraces down the slope.
25. Mr. Okumu practices organic gardening in his farm. Which among the following is **not** a practice for organic gardening for peas?
    A. Use of organic manure instead of fertilizers.
    B. Use of seeds free from pest and diseases.
    C. Handpicking the pests once spotted.
    D. Use of pesticides to kill pest.

HOME SCIENCE

26. Mrembo was told to plan for their dinner one day. Which one of the following factors was **not** important to consider?
    A. Food available.
    B. Variety in the meal.
    C. The time of eating.
    D. Number of people.
27. Mr. Ngari was teaching dry fat frying method of cooking. He asked his learners to mention foods that can be cooking using dry fat frying. They gave their answers as follows:
    Kylen - Fish
    Angeline - Arrowroots
    Chloe - Chicken
    Natalie - Bread
    Who among them was **wrong**?
    A. Angeline
    B. Kylen
    C. Natalie
    D. Chloe
28. Madam Mugambi asked 4 learners to state the food they had taken during supper the previous night. They stated as follows;
    Atieno: Ugali, eggs, kales.

Levis: Chapati, green grams, meat.
Judy: Creen bananas, potatoes, avocado.
Juma: Spaghetti, rice, chicken.
Who among the following learners took a balanced diet?

A. Juma
B. Levis
C. Judy
D. Atieno

29. Non communicable diseases can be caused by all the following **except?**
    A. excess intake of sugar
    B. using alcohol
    C. regular exercises
    D. eating junk food
30. Makini loves using different kinds of cosmetics on her face. The following are dangers that she can face **except?**
    A. eye irritation
    B. soothing the skin
    C. itchiness of the skin
    D. sneezing
31. Janet prepared the shopping list shown below.

	Item	**Quantity**	**Amount**
1	Maize flour	2 packets	500.00
2	Tissue paper	10 rolls	450.00
3	Tomatoes	1 kilogram	300.00
4	Bread	1 loaf	80.00
5	Milk	2 packets	100.00
6	Pens	2	100.00

What did Janet forget to do?

A. Adding the total amount.
B. Indicate the shop
C. Adding the tiotal amount.
D. Spending more money.

32. Karau's lower front part of his neck seems to be swelling. His voice is hoarse and has difficulties swallowing food. Which nutritional deficiency disorder does Karau suffer from?
    A. Anaemia
    B. Kwashiorkor
    C. Constipation

D. Goitre

33. Njoroge had a gaping seam on his school short. Which of the following stitches would Njoroge use to repair his short.
    A. Hemming
    B. Chain stitch
    C. Backstitches
    D. Satin stitches
34. One of the following is a reason why we preserve meat. Which one?
    A. To remove fat
    B. To make it more
    C. To make it tastier
    D. To make it last longer

35. Mr Lee listed the following signs and symptoms of a certain nutritional deficiency disease.

    i. Brownish thin hair.
    ii. Swollen body parts like arms, feet and face.
    iii. Sores at the corners of the mouth.
    iv. Protruding belly.

    Which disease was he talking about?

    A. Kwashiorkor
    B. Obesity
    C. Rickets
    D. Marasmus.

PHYSICAL AND HEALTH EDUCATION

36. Which one of the following does not happen on the command 'on your marks' during bunch start?
    A. Place the legs with toes approximately in line with the heel of the front foot.
    B. Place both feet behind the starting line.
    C. Raise the hips above the shoulders.
    D. Keep the head in line with the body, eyes focused ahead down on the lane.
37. In which method of finishing a race does the athlete bend, push both arms backwards and touch the finishing line with the chest?
    A. Drop finish

B. Shoulder shrug
C. Run through finish
D. Bunch start

38. The method of clearing the bar in high jump that involves the legs making a criss-crossing action over the crossbar during flight is called
    A. Western Roll Technique
    B. Fosbury Flop
    C. Straddle Technique
    D. The scissor technique
39. In which method of finishing a race does the athlete bend, push both arms backwards and touch the finishing line with the chest?
    A. Drop finish
    B. Shoulder shrug
    C. Run through finish
    D. Bunch start

40. Which of the following is the **correct** sequence for the swing kick technique in ropework?
    A. Swing the leg forward then sideways.
    B. Swing the leg backward and then sideways.
    C. Swing the leg to the left and then to the right.
    D. Swing the leg backward then swing forward.
41. Who is the only player on the field of play during a soccer game, that can touch the ball with hands?
    A. Midfielder
    B. Striker
    C. Defender
    D. Goalkeeper
42. Which one of the following is **not** a fault in volleyball game?
    A. Serving the ball over the net.
    B. Stepping on or over the line on a serve.
    C. Hitting the ball twice in a row.
    D. Reaching under the net and crossing the line.
43. Tackling in handball involves
    A. throwing the ball in the goal.
    B. catching the ball using a 'w' formation.
    C. stopping an attacking player with the hands and chest.
    D. rolling the ball on the ground continuously.
44. When playing netball, which positions are not allowed in the **D**?
    A. Goal defence
    B. Goal shooter
    C. Centre

D. Goal attack

45. How many bases are there on the softball field, excluding home plate?
    A. 3
    B. 4
    C. 2
    D. 5
46. Which one of the following is a defence skill in a game of kabadd?
    A. Hand touch
    B. Toe-touch
    C. Foot touch
    D. Ankle hold
47. Which of the following is the correct body position during the inverted breast stroke?
    A. The body should lie horizontally on the back with the hips slightly above the water.
    B. The body should lie horizontally with the chest, head and face in the water.
    C. The body should lie horizontally on the back with the hips wholly above the water.
    D. The body should lie horizontally on the back with the legs bent.
48. A throw that starts play in a game of frisbee or after a score is called
    A. a huck
    B. a dump
    C. a slice
    D. a pull
49. During outdoor activities, conflicts can be avoided in three of the following was **except** one. Which one is it?
    A. Job sharing.
    B. Poor communication.
    C. Making use of volunteers.
    D. Giving support and encouragement to group members.
50. Which of the following is an importance of cool down activities?
    A. Muscles become warm.
    B. The blood begins to warm up.
    C. Helps to prevent injuries.
    D. Your muscles relax without being sone.

Contact 0724333200/0795491185 for marking schemes or order online at www.kenyaeducators.co.ke

KPSEA 2023 FINAL REVEAL SERIES

PRE-KPSEA NOVEMBER 2023 EXAMS

KISWAHILI

SAA 1 DAKIKA 40

KILA LA HERI KWA WATAHINIWA WOTE WA KPSEA 2023 !!

Swali la 1 hadi la 5

Soma mazungumzo haya kisha ujibu maswali:

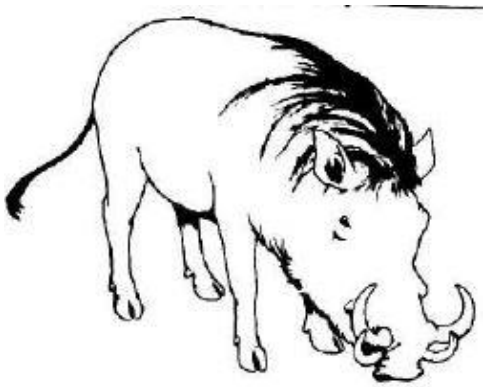

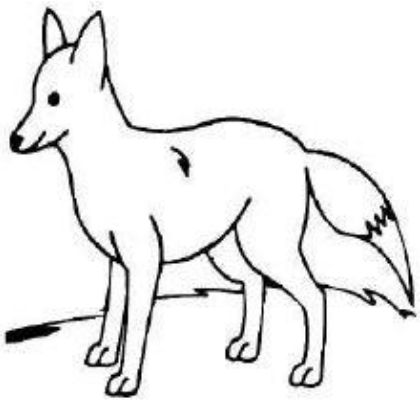

Kaka Mbweha: *(Akicheka kwa kejeli)* Bi. Ngiri, mkulima hodari wa mihogo anayeheshimika katika kanda ki, hujambo?

Bi. Ngiri: *(Akihema kwa uchovu, mzigo alio nao kichwani unaonekana kumlemea)* Sijambo, lakini nina swali. Unacheka nini? Ama ndio njia yako ya kumfariji anayetaka kuchanika kwenye mpini siku nzima?

Kaka Mbweha: *(Anacheka zaidi)* Ati kuchanika kwenye mpini? Wachapa kazi kama mimi hawana haja ya kujichosha. Wanafanya kazi kwa kutumia akili.

Bi. Ngiri: *(Kwa dharau)* Mhhh! Heri nyinyi mabingwa wa kutumia akili. Sisi wengine inabidi tujikaze kisabuni ili tupate riziki.

Kaka Mbweha: *(Akionyesha kushangaa)* Nyinyi wengine! Wewe na kina nani? Je, huna habari kwamba rafikiyo Sungura hapandi wala kuvuna lakini daima ana shibe?

Bi. Ngiri: *(Kwa sauti ya chini)* Hayo ya Sungura hayanihusu ndewe wala sikio. Isitoshe, unavyoona nimechoka. Shamba langu la mihogo liko umbali wa kilomita kumi na tano kutoka kwangu. Bado nina mlima mmoja wa kukwea ndipo nifike. Kaka Mbweha: Haya basi niazime vipande viwili vya mihogo. Nitarejesha nitakapovuna.

Bi. Ngiri: Kaka Mbweha, umesahau kuwa tayari una deni langu la mihogo? Lipa hilo kwanza.

Kaka Mbweha: *(Kwa unyenyekevu)* Nitalipa tu.

Bi. Ngiri: Utanilipa mihogo ilhali hukuvuna? Unastahili kufanya kazi kwa bidii. Kumbuka ajizi ni nyumba ya njaa.

1. Bi. Ngiri anasifika kwa sababu gani?
   A. Bidii
   B. Ukulima
   D. Urafiki
2. Wachapa kazi kama mimi hawana haja ya kujichosha.' Kauli hii inaonyesha tabia gani ya Kaka Mbweha?
   A. Yeye ni mvivu
   B. Ana jitihada kazini
   C. Ana akili
   D. Ana ukarimu
3. Maneno, 'Tujikaze kisabuni yametumika katika mazungumzo. Ni tamathali gani ya lugha?
   A. Kitendawili
   B. Methali
   C. Nahu
   D. Tashbihi
4. Wahusika katika mazungumzo haya ni _____
   A. watu
   B. Mifugo
   C. wanyamapori
   D. ndege
5. Kisawe cha neno kukwea kwa mujibu wa kifungu hiki ni nini?
   A. Kupanda
   B. Kushuka
   C. Kuteremka
   D. Kupumzika

<u>Swali la 6 hadi la 9</u>

Soma kifungu kifuatacho kisha ujibu maswali.

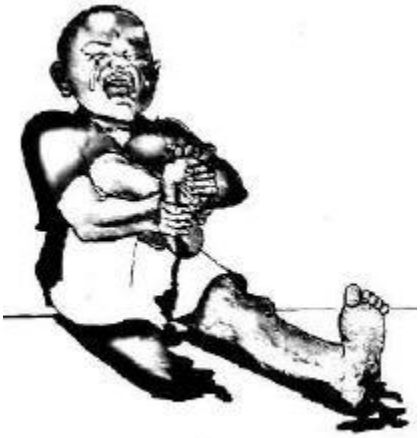

Siku moja mimi na sahibu yangu Dan tulikuwa tukipalilia mimea kwenye mradi wetu shuleni, Tulipiga gumzo huku tukiipinda migongo yetu. Ghafla bin vuu, sahibu yangu Dan alipasua ukemi. Alikuwa amejidunga kwenye mguu wake wa kulia! Bila kupoteza muda, nilikimbia hadi kwenye ofisi ya mwalimu wa zamu na kumuarifu kilichokuwa kimetokea. Bi Okero, aliyekuwa mwalimu wa zamu alichukua hatua mara moja. Aliwaita maskauti wapatao watatu tukaandamana nao.

Tulipofika alipokuwa ameketi Dan, Bi Okero aliwaelekeza maskauti jinsi ya kumpatia majeruhi huduma ya kwanza. Walichukua kitambaa safi na kufunga jeraha. Damu ilipokoma kutoka waliosha lile eneo kwa maji safi yaliyotiwa chumvi. Kisha walifunga kidonda bandeji na kumpeleka Dan kwenye zahanati iliyokuwa karibu. Tangu siku hiyo niliamua kujiunga na chama cha maskauti.

6. Dan alikuwa akifanya nini alipoumia?
   A. Akifyeka
   B. Akinyunyizia mimea maji
   C. Akiondoa magugu shambani kwa jembe
   D. Akikata matawi ya mimea
7. Je, ni nini kisichoonyesha kwamba Bi Okero anawajibika?
   A. Alikuwa katika zamu.
   B. Alichukua hatua mara moja.
   C. Aliwaelekeza maskauti kumpa majeruhi huduma ya kwanza.
   D. Alijiunga na chama cha maskauti.
8. Kisawe cha zahanati ni nini?
   A. Hospitali
   B. Kliniki
   C. Dispensari
   D. Wadi
9. Bi Okero aliwaelekeza maskauti jinsi ya kumpatia majeruhi huduma ya kwanza.' Je, majeruhi ni nani?

A. Mgonjwa mahututi
B. Mtu aliyejeruhiwa
C. Mtu aliyepata nafuu
D. Kiongozi wa maskauti

Swali la 10 hadi la 12

Soma kifungu kifuatacho kisha ujibu maswali.

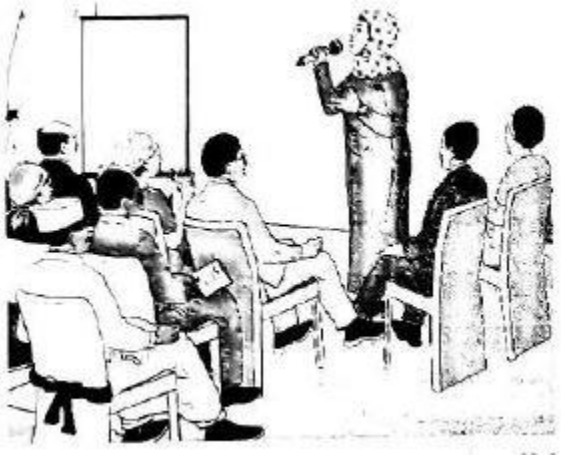

Baraka alikuwa kiongozi wa kijiji cha Mwanga. Kiongozi huyu alijulikana kwa ushauri wake kwa wanakijiji. Ushauri huu ulilenga zaidi njia bora za kuwekeza. Aliwapenda wanakijiji wake nao wakampenda kwa sababu ya uongozi wake mzuri.

Baraka na wanakijiji walifanya mikutano mara kwa mara. Katika mikutano hii walijadili njia mbalimbali za kuendeleza miradi katika kijiji chao.Umuhimu wa elimu ulisisitizwa. Kwa hivyo, wazazi na walezi waliwapeleka watoto wao shuleni bila kulazimishwa. Walitambua kuwa elimu inaleta heri maishani.

Wakulima walipewa mafunzo kuhusu kilimo bora. Walifundishwa kuhusu kilimo biashara. Walifundishwa kuhusu umuhimu wa kupanda mbegu zinazofaa kwa kila msimu. Waliwekeza katika kilimo wakapata mavuno tele. Wanakijiji walipata chakula cha kutosha. Mavuno ya ziada yaliuzwa. Wanakijiji hawa walipata faida kubwa. Kutokana na pesa walizopata waliendeleza kilimo. Isitoshe, walianzisha miradi ya ufugaji kuku, nyuki na
sungura.

Wafanyabiashara nao walipata maarifa ya kuboresha biashara zao. Walianzisha vikundi vya kuweka akiba na kukopeshana pesa. Biashara zao zikaimarika.

Sifa za kijiji cha Mwanga zilienea kote. Wageni kutoka vijiji jirani walikuja kujifunza jinsi ya kujiendeleza. Baraka na wanakijiji waliwapokea na kuwapa maarifa ya kuwekeza.

10. Baraka alijulikana sana kwa sababu gani?

A. Uwekezaji
B. Upendo
C. Mawaidha
D. Uongozi

11. Kwa nini wazazi waliwapeleka watoto wao shuleni?
    A. Umuhimu wa elimu ulisisitizwa katika mikutano
    B. Walilazimishwa na Baraka
    C. Walianzisha miradi
    D. Watoto walijipeleka
12. Wafanyabiashara walianzisha vikundi vya kuweka akiba na kukopeshana pesa.' Neno akiba lina maana gani?
    A. Pesa za ziada anazopata mtu baada ya kuuza kitu.
    B. Pesa anazochukua mtu kutoka kwa mwingine ili alipe baadaye.
    C. Pesa anazopata mtu baada ya kufanya biashara.
    D. Pesa zinazowekwa kwa sababu ya matumizi ya baadaye.

Swali la 13 hadi la 15

Soma kifungu kifuatacho kisha ujibu maswali.

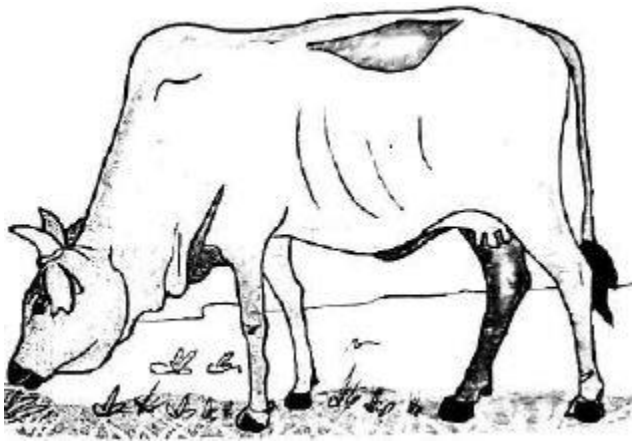

Ng'ombe ni mnyama ambaye anafugwa na binadamu. Mnyama huyu ana manufaa tele kwetu. Kwanza kabisa, huchinjwa ili tupate nyama. Ngozi yake hutumiwa kutengeneza bidhaa kama vile viatu na kanda zinazofungwa viunoni.

Ng'ombe jike hutupatia maziwa. Tunayatumia maziwa kupikia chai na pia kuyanywa. Jibini, ambacho ni chakula kitamu kwetu, hutengenezwa kutokana na maziwa yayo hayo. Mbali na nyama, ngozi na maziwa, Ng'ombe pia huuzwa. Fedha zinazotokana na mauzo hayo huweza kutumika kutimiza mahitaji mbalimbali. Fahali nao huenda wakatumika kulima mashambani. Isitoshe, tunaipata samadi kutoka kwa Ng'ombe. Samadi huweza kutumiwa kama mbolea.

13. Ni manufaa mangapi ya ng'ombe yaliyotajwa katika kifungu hiki?

A. Saba
B. Sita
C. Kumi
D. Matano

14. Kulingana na kifungu hiki ni ng'ombe yupi hutumiwa kulima?
    A. Wa kike
    B. Wa kiume
    C. Ndama
    D. Wa kike na wa kiume
15. Kati ya vitu hivi ni gani hatupati kutoka kwa ng'ombe wa kiume?
    A. Samadi
    B. Nyama
    C. Ngozi
    D. Maziwa

Swali la 16 hadi la 20

Soma kifungu kifuatacho. Kina nafasi 16 mpaka 20. Kwa kila nafasi umepewa majibu manne. Chagua jibu lifaalo zaidi kati ya yale uliyopewa.

Timu ya Bingwa ilishinda mechi ya fainali. Ushindi ___16__ ulitokana na ushirikiano au __17___ waokatika mazoezi. Wachezaji wote walikuwa wenye bidii ___18__ mchwa. Baada ya mechi, wachezaji waliondoka uwanjani wakishangiliwa na ___19___ Timu pinzani ___20__ wao katika kwamba imepoteza mechi hiyo.

	A	B	C	D
16	yao	wao	kwao	mwao
17	utaratibu	utengano	umoja	uzalendo
18	kama	kama vile	kwa sababu	kuliko
19	refa	golikipa	walinzi	mashabiki
20	haijaamini	haitaamini	haiamini	haikuamini

Swali la 21 hadi la 30

Chagua jibu sahihi.

21. Chagua sentensi ambayo ina maneno yenye silabi tatanishi.
    A. Uga ule umenyunyiziwa unga wa chokaa.
    B. Sisi tunapenda kwenda pwani likizoni.
    C. Jungu alilopikia nyama juzi limesafishwa.

D. Wale wamechuma maua na kuyauza mbali.

22. Zifuatazo ni jozi za maneno. Ni jozi gani iliyo na vimilikishi?
    A. Huyu, yule
    B. Changu, lake
    C. Tatu, tele
    D. Bora, hodari.
23. Chagua neno ambalo linapatikana katika ngeli ya U - I:
    A. Mkebe
    B. Mtoto
    C. Unywele
    D. Meza
24. Katika kamusi, maneno hupangwa kulingana na herufi za alfabeti. Kati ya Maneno haya ni gani litakuja mwanzo?
    A. Gonga
    B. Ganda
    C. Gamba
    D. Godoro
25. Kati ya sentensi hizi, ni gani haina kiwakilishi?
    A. Mimi huenda shuleni kila siku.
    B. Huyu anasoma kwa bidi.
    C. Watano watapewa zawadi.
    D. Viatu vitatu vimeoshwa.
26. Andika sentensi ifuatayo katika wingi. Wavu wa mvuvi unastahili kuwa na shimo kubwa.
    A. Nyavu za mvuvi zinastahili kuwa na shimo kubwa.
    B. Wavu wa wavuvi unastahili kuwa na mashimo makubwa.
    C. Nyavu za wavuvi zinastahili kuwa na shimo kubwa.
    D. Nyavu za wavuvi zinastahili kuwa na mashimo makubwa.
27. Kanusha sentensi ifuatayo: Maseremala watatutengenezea madawati.
    A. Maseremala hawatatutengenezea madawati.
    B. Maseremala hawajatutengenezea madawati.
    C. Maseremala hawakututengenezea madawati.
    D. Maseremala hawatutengenezei madawati.
28. Andika sentensi ifuatayo katika hali ya ukubwa. Mlango ulipakwa rangi ukapendeza.
    A. Malango yalipakwa rangi yakapendeza.
    B. Kilango kilipakwa rangi kikapendeza.
    C. Lango lilipakwa rangi likapendeza.
    D. Milango ilipakwa rangi ikapendeza.
29. Umesimuliwa hadithi na mlezi wako. Sasa ni wakati wa kulala. Chagua maagano utakayotumia kumuaga mlezi wako.
    A. Kwaheri
    B. Alamsiki
    C. Buriani
    D. Safiri salama
30. Chagua methali isiyohusu malezi.
    A. Mtaka cha mvunguni sharti ainame

B. Mtoto akibebwa hutazama kisogo cha nina.
C. Mtoto umleavyo ndivyo akuavyo.
D. Asiyefunzwa na mamaye hufunzwa na ulimwengu

Contact 0724333200/0795491185 for marking schemes or order online at www.kenyaeducators.co.ke

KPSEA 2023 FINAL REVEAL SERIES

PRE-KPSEA NOVEMBER 2023 EXAMS

KISWAHILI INSHA

DAKIKA 40

KILA LA HERI KWA WATAHINIWA WOTE WA KPSEA 2023 !!

INSHA

Andika insha kuhusu:

Barua rasmi kwa mwalimu anayesimamia chama cha mazingira ukimwomba nafasi ya kujiunga na chama hicho.

Contact 0724333200/0795491185 for marking schemes or order online at
www.kenyaeducators.co.ke

Contact 0724333200/0795491185 for marking schemes or order online at
www.kenyaeducators.co.ke

KPSEA 2023 FINAL REVEAL SERIES

PRE-KPSEA NOVEMBER 2023 EXAMS

MATHEMATICS

Time: 2 Hours

SUCCESS TO ALL KPSEA 2023 CANDIDATES!!

In a certain county, there are six hundred and sixty thousand, six hundred and six people. What is the number of people written in symbols?

A. 666606
B. 660606
C. 6006606
D. 666666

2. There were 94569 antelopes in our country. What is the place value of digit 4?
   A. Tens of thousands
   B. 90000
   C. Thousands
   D. 9000
3. Abdi had shs. 94578 in his bank account. What was the amount rounded off to the nearest thousand?
   A. 90,000
   B. 94600
   C. 95000
   D. 94000
4. A square mat is 28cm long. What is the area of the mat?
   A. $112cm^2$
   B. $56cm^2$
   C. $784cm^2$
   D. $784cm^2$
5. Grade 6 learners of Bidii primary school used the digits 4, 9, 7, 2 and 0 to form numbers. Which is the smallest 5 digit number that can be formed by the digits?
   A. 20479
   B. 97420
   C. 24890
   D. 02479

6. The amount paid by five different companies was as follows.

Company	W	X	Y	X
Amount	695624	695246	695462	695642

Which company paid the highest amount of money?

A. Z
B. W
C. Y
D. X

7. In a certain school there were 956 pupils. Each pupil was given 18 books. How many books were given out altogether?
A. 8604
B. 974
C. 17208
D. 53 remainder 2

8. What is the shortest possible length of rope from which equal pieces of ropes measuring 15cm, 20cm and 40cm can be cut?
A. 5cm
B. 240cm
C. 60cm
D. 120cm

9. Martha had ¾ litres of milk. She used $^{1}/_{3}$ litres to make tea. How much milk remained?
A. $1\ ^{1}/_{12}$
B. 2L
C. ½L
D. $^{5}/_{12}$L

10. Moses scored $^{17}/_{20}$ in Mathematics. What was his mark expressed as a percentage?
A. 85%
B. 17%
C. 68%
D. 75%

11. The length of a square room is $7^{2}/_{5}$ What is the area of the room?
A. $14^{4}/_{5}m^2$
B. $49^{4}/_{25}m^2$
C. $54^{19}/_{24}m^2$
D. $29^{3}/_{5}m^2$

12.

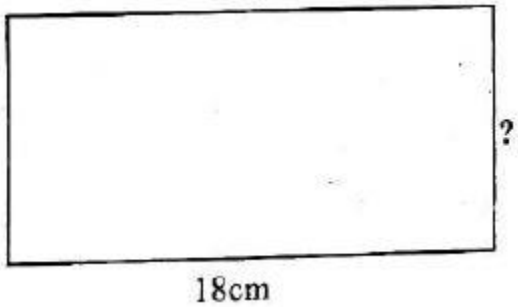

The perimeter of the rectangle below is 60cm. The length of the rectangle is 18cm. What is the width of the rectangle?

A. 15cm
B. 12cm
C. 24cm
D. 42cm

13. The distance from Nathan's home to school is 2km 90m. What is the distance in metres?
A. 290m
B. 2090m
C. 2900m
D. 20090m

14. Grade 6 learners were asked to convert $^{2}/_{5}$ into a decimal. Who gave the correct answer?
A. Agnes - 0.4
B. James - 0.6
C. Peter - 0.25
D. David - 0.75

15. Which of the following is not a value of pi (π)?
A. $3^{1}/_{7}$
B. 3.14
C. $^{22}/_{7}$
D. $3^{1}/_{6}$

16. After a. athletic competition, 56 litres of Juice was prepared for de athletes. If they drank 39 litres of the juice, how much juice remained in millilitres?
A. 17 ml
B. 170 ml
C. 17 000 ml
D. 1 700 ml

17. The length of a ribbon is 25cm 6mm. What is the length of the ribbon in millimetres?
A. 2560mm
B. 31mm
C. 256mm
D. 216mm

18. Grade 6 learners were required to rearrange the following numbers in an ascending order. Which of the following is the correct order

A. 155755, 157555, 155575, 155557
B. 155557, 155575, 155755, 157555
C. 157555,155575,155755,155557
D. 155755,155575,157555,155557

19. Change $^{72}/_{7}$ into improper fraction.
    A. $7^{2}/_{7}$
    B. $^{2}/_{72}$
    C. $^{72}/_{2}$
    D. $10^{2}/_{7}$
20. Eunice was playing a digital game. She scored 19.8439 points. What is the place value of digit 3?
    A. Thousandths
    B. Hundredths
    C. Tenths
    D. Thousands
21. Grade 6 learners were asked to solve the problem shown below.
    32 – 27 ÷ 9 + 5
    Who gave the correct answer?
    A. Jeremy - 34
    B. Tess - 24
    C. Tehilla - $5^{5}/_{9}$
    D. Malcolm - 18
22. Richard bought 8 ¼ kg of meat. His wife cooked 2 ¾kg of it. What amount of meat remained?
    A. 4½ kg
    B. 6kg
    C. 11kg
    D. 5 ½kg
23. Gift bought three trays of eggs for her business. On her way home, ten eggs broke. How many eggs was she left with? [a tray has 30 eggs]
    A. 27
    B. 90
    C. 60
    D. 80

24. How many ¼kg packets of bread can one get from 28kg?
    A. 7
    B. 56
    C. 14
    D. 112
25. Work out 18.4 – 8.456
    A. 9.056

B. 9.944
C. 10.056
D. 10.944

26. What is the next number in the sequence below?
2, 4, 8, 16, 32, ___
A. 64
B. 60
C. 48
D. 40

27. Write the fraction $^{48}/_{72}$ in its the simplest form.
A. $^{24}/_{36}$
B. $^{12}/_{18}$
C. $^{2}/_{3}$
D. $^{3}/_{4}$

28. Joan had 5893 marbles. She gave Ken 2368 marbles. She later bought 1965 marbles. How many marbles did Joan have at the end?
A. 3525
B. 1560
C. 10226
D. 5490

29. An athlete took 12minutes and 40seconds to complete a race. What was the time taken in seconds?
A. 760 seconds
B. 720 seconds
C. 1240 seconds
D. 160 seconds

30. The table below shows the price of items in a shop.

Item	Price
One packet of milk	shs. 60.00
1 loaf of bread	shs. 72.00
2kg of maize flour	shs. 250.00
1kg of rice	shs. 180.00

Marion bought two packets of milk, 1 loaf of bread, 1kg of rice and 2kg of maize flour. She gave the shopkeeper shs. 1000 note. How much balance did she get?

A. shs. 622
B. shs. 378
C. shs. 562
D. shs. 438

KPSEA 2023 FINAL REVEAL SERIES

PRE-KPSEA NOVEMBER 2023 EXAMS

SOCIAL STUDIES, CREATIVE ARTS & RE

Time: 2 Hours

SUCCESS TO ALL KPSEA 2023 CANDIDATES!!

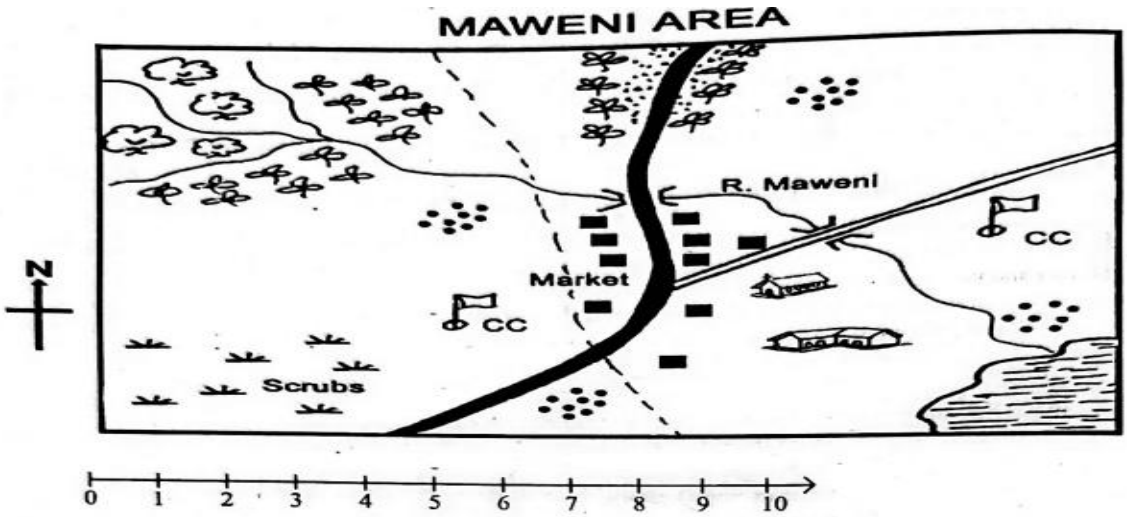

KEY

	Tarmac road		Church
C.C	Chief's Camp		Locational boundary
	Tea		Forest
	Murram road		Settlement
	Coffee		River and Bridge
	Permanent buildings		Lake
	School		

1. The land in Maweni area slopes from
   A. North to West
   B. West to South
   C. North West to South East
   D. South East to North.
2. Which type of climate is experienced in the Northern part of Maweni area?
   A. Hot and dry.
   B. Wet and cool.
   C. Cool and wet.
   D. Hot and wet.
3. The **main** means of transport in Maweni area is
   A. road
   B. air
   C. water
   D. pack animals.
4. The following shows that Maweni area is developed except the presence of
   A. farms
   B. factories
   C. roads!
   D. markets
5. Maweni area is **likely** to be headed by a
   A. Chief
   B. Governor
   C. County commissioner
   D. Member of County Assembly.
6. Which of the following is an indigenous beef cattle?
   A. Zebu
   B. Fresian
   C. Jersey
   D. Ayrshire.
7. Which of the following is a characteristic of large-scale farming?
   A. Use of simple tools.
   B. Crops are grown for home use.
   C. Large tracks of land are cultivated.
   D. Use of family labour.
8. Grade 6 learners wanted to practice fishing. Which main inland fishing ground in Kenya can they visit?
   A. Lake Turkana
   B. Lake Victoria
   C. River Tana
9. Which language group in Eastern Africa has the least number of people?
   A. Bantu
   B. Cushites
   C. Semites
   D. Nilotes

Contact 0724333200/0795491185 for marking schemes or order online at www.kenyaeducators.co.ke

10. A tourist visited our country and saw writings on a banner at the airport about a citizen. Who is a citizen? A
    A. family member
    B. person who owns property
    C. person who runs from his/her country
    D. person who belongs to a particular country.
11. During a group discussion, Grade 6 pupils listed the following examples of plains. Which answer did they give wrong?
    A. Lotikipi
    B. Nyambene
    C. Bilesha
    D. Kano.
12. Which of the following is **not** an element of weather?
    A. Temperature
    B. Sunshine
    C. Cloud cover
    D. Rain
13. Kibwana school has different leaders. Grade 6 learners asked their teacher to help them identify sections of leadership in the school. Which section of leadership is top in the structure in a school?
    A. Head teacher
    B. Deputy head teacher
    C. Board of management
    D. Parents.
14.

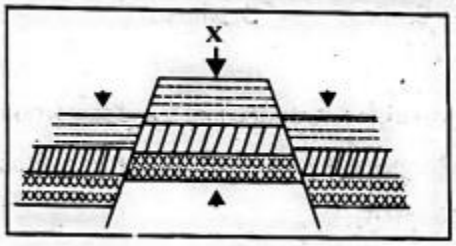

The figure below shows a land forming process.

The force marked X is
    A. compression force
    B. upthrust force
    C. tension force
    D. inertia.
15. Which one of the following is not a block mountain?
    A. Aberdares Mountain
    B. Mt. Pare
    C. Mt. Ruwenzori
    D. Mt. Kenya

PART B: MUSIC

16. Which of the following songs is wrongly matched with the purpose it serves?
    A. Patriotic - Praise leaders of a country.
    B. Popular - Pass a certain message.
    C. Lullaby - Comfort babies.
    D. D. Sacred - Please God.
17. Which of the following values **cannot** be learnt from the East African Community Anthem?
    A. Selflessness
    B. Patriotism
    C. Tribalism
    D. Peace.
18. Grade six learners sang the song '**Tushangilie Kenya**' during a Nationa day celebration. The boys sang in bass and tenor while the girls sang in soprano and alto. We can say that this song was sung in
    A. unison
    B. harmony
    C. voice parts
    D. genders.
19.

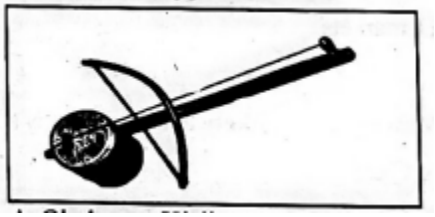

Anita came across the wind instrument below. Identify its name and the community where it is used in folk song performance.

    A. Obokano-Kisii
    B. Adeudeu-Teso
    C. Orutu - Luo
    D. Sukuti-Luhya.
20. When playing a chivoti, we can change the pitch of the tune by
    A. covering and uncovering the holes.
    B. pressing softly all the holes.
    C. pressing hard all the holes.
    D. only covering the holes.
21. Kilumi dancers carried drums to perform in Music Festivals. The performers wore sisal skirts and decorated themselves with necklaces. The presentation was good but its ending did not please the judges. Which feature of a folk song did they fail to apply at the end?
    A. Instrumentation
    B. Costumes
    C. Climax
    D. Participants.

Contact 0724333200/0795491185 for marking schemes or order online at www.kenyaeducators.co.ke

22.

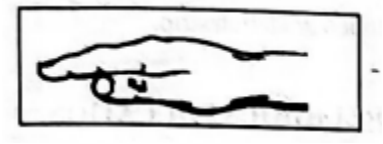

Which solfa syllable is shown below?

    A. do
    B. mi
    C. re
    D. ti
23. Sofi wanted to make a drum. Which of the following materials was she likely to use?
    A. Hollow wood, animal skin, string.
    B. Hollow wood, piece of cloth, strings.
    C. Hollow wood, animal skin, metal rod.
    D. Hollow wood, piece of cloth, animal skin.
24. Grade 6 pupils were asked to identify the French rhythm name given to a semibreve. What was their correct response?
    A. Ta-te
    B. Taa-aa
    C. Taa-aa-aa-aa
    D. ta-te-taa
25. During Music Festivals, a certain group of performers presented a folk song and the audience understood its message clearly. This was probably due to
    A. many facial expressions
    B. correct diction
    C. varied gestures
    D. high tempo.

PART C: ART AND CRAFT

26. Which factor is NOT considered when drawing two overlapping cylindrical forms?
    A. Proportion of forms
    B. Balance of forms
    C. Variation of lines
    D. Inadequate space
27. Which one is NOT a 3-D artwork?
    A. sculpture
    B. pottery
    C. drawing
    D. marionette

26. Shakilla wanted to draw a still life drawing. Which one of the following **cannot** be used to draw a still life?
    A. Imagination

B. Tracing
C. Observation
D. Memory.

27. Linet was preparing to mount her artwork for an exhibition. Which of the following factors was she **not** likely to consider?
    A. Proper labelling of the artwork.
    B. Adequate lighting of the exhibition room.
    C. Good arrangement of the artwork.
    D. Suitable background music
28. Grade 6 pupils collected the following materials for making a door mat. Which of the following is an artificial material?
    A. Raffia
    B. Acrylic yam.
    C. Reed
    D. Sisal fibre.
29. John was making improvised crayons using bee wax. Which of the following explains why he used two containers when melting the wax?
    A. To prevent fire accidents since wax is flammable.
    B. To enable the colour to mix well with the wax.
    C. To melt slowly.
    D. To ensure consistency in melting.
30. Grade 4 pupils were provided with dye, strings, small stones and a white fabric for a dye and tie lesson. Which of the following techniques of tie and dye were they performing?
    A. Knotting
    B. Pleating
    C. Folding
    D. Stamping
31. A grade 4 pupil was preparing to paint an imaginative composition. However, he noticed that his brush was missing. Which of the following materials would he not use to improvise a paint brush?
    A. Sisal fibre
    B. Feathers
    C. A sponge
    D. Grass.
32. Celestine, a photographer was hired to take photos during a wedding ceremony. Which of the following aspects of photography was she not likely to observe
    A. Centering of the subject
    B. Proportionality
    C. Background
    D. ighting.
33. The following are conventional mounting materials except:-
    A. Banana fibres
    B. Manilla paper
    C. Mounting board
    D. Catridge paper

PART C: RELIGIOUS EDUCATION PART 1: Choose a section you have prepared for. Each section has 15 marks

CHRISTIAN RELIGIOUS EDUCATION

36. Who among the following people worked for 14 years in order to get the girl he loved?
    A. John
    B. Job
    C. David
    D. Jacob.
37. Jesus promised to send His disciples a helper whom he sent on the day of Pentecost. On that day, many people were filled with
    A. tongues
    B. fire
    C. holy spirit
    D. life.
38. In the parable of the good Samaritan, the man who fell into the hands of robbers was going to
    A. Jericho
    B. Bethany
    C. Jerusalem
    D. Samaria.
39. Which one of the following is not part of God's creation?
    A. Water
    B. Soil
    C. Car
    D. Man
40. During the baptism of Jesus, the Holy Spirit came down in form of a
    A. pigeon
    B. dove
    C. duck
    D. raven.
41. During break time, you find your best friend opening your bag without your permission. What is the best action to take?
    A. Report to the teacher.
    B. Forgive him and tell him to ask for anything he wants.
    C. Discuss the act with your friends.
    D. Stop your friendship.
42. The following are reasons why Christians read the Bible. Which one is not? To
    A. strengthen relation hip with God
    B. get guidance on various issues
    C. strengthen faith in God
    D. pass exams.
43. Sharing work and resources promotes all the following **except**

A. love
B. unity
C. peace
D. hatred.

44. Which of the following parables reminds christians never to give up in life? The parable of
    A. the friend at midnight
    B. Pharisee and the tax collector
    C. the three servants
    D. the lost coin.
45. On the way from School, Ali saw two boys fighting. What should he do?
    A. Stop them.
    B. Report them
    C. Reconcile them
    D. Run away.
46. When the first humans disobeyed God, they
    A. were rewarded
    B. were chased from the Garden of Eden
    C. reconciled with God
    D. died.
47. When Moses was taking care of the flock, he saw a burning bush. When he went near it,
    A. he was burned
    B. a voice told him to take off his shoes
    C. his stick changed to a snake
    D. one of the sheep disappeared.
48. The Bible is divided into the Old and the New Testament. How many books does the Old Testament have?
    A. 66
    B. 27
    C. 39
    D. 47
49. When Jonah was sent to Nineveh by God, he disobeyed. What did he do?
    A. He was swallowed by a big fish.
    B. He escaped to another place.
    C. God left him alone.
    D. He stayed at home and did nothing.
50. Which of the following books of the Bible is a prophetic book?
    A. Isaiah
    B. Mathew
    C. Genesis
    D. 1st kings.

PART 2: ISLAMIC RELIGIOUS EDUCATION 3

36. Which one of the following surahs of the holy Qur'an clearly explains the events of the day of judgement?
    A. Maun
    B. Nasr
    C. Zilzala
    D. Dhuha
37. Grade 5 learners were discussing about the first revelation. Which one of the following surahs did they identify as the first to be revealed?
    A. Fatiha
    B. Nas
    C. Falaq
    D. Alaq
38. When the prophet lost one of his sons, the Quraish mocked him saying that he had been cut off. Which surah did Allah reveal to console him?
    A. Asr
    B. Kawthar
    C. Nasr
    D. Tiyn.
39. How old was the prophet when he lost his mother?
    A. 6 years
    B. 8 years
    C. 10 years
    D. 40 years
40. Which one of the following brings love among the Muslims according to the hadith of the prophet (S.A. W)?
    A. Fasting
    B. Swalah
    C. Hajj.
    D. Greetings
41. Muslims are allowed to take Tayammam when
    A. water is not available
    B. water is very cold
    C. one has to buy water
    D. there is a lot of sand and dust around.
42. Which one of the following statements is **true** about the angels of Allah? They
    A. received books
    B. preached Islam
    C. advice Allah
    D. obeyed the command of Allah,
43. Angels are created from
    A. nar
    B. clay
    C. nur
    D. water...

44. When Hussein was on his way back home, he saw some Muslims who were standing throughout their prayer. Which prayer were they performing?
    A. Eid
    B. Jum'aa
    C. Janaza
    D. Dhuhr.
45. The first muadhin was called by
    A. Umar
    B. Bilal
    C. Abubakar
    D. Ali.
46. A prophet of Allah was thrown in fire to burn off but Allah (S.W) ordered fire, "***Be cool and safe on my servant'***. This was Prophet
    A. Nuh (A.S)
    B. Yusuf (A.S)
    C. Musa (A.S)
    D. Ibrahim (A.S).
47. How many brothers did Prophet Yusuf (A.S) have?
    A. 11
    B. 10
    C. 12
    D. 13
48. What are Hadith?
    A. Stories of Prophets.
    B. Sayings of Swahabas.
    C. The history of Islam.
    D. Sayings of the Prophet.
49. In the hadith of the prophet, we learn that Allah (S.W) judges people basing on their
    A. actions
    B. appearance
    C. wealth
    D. race.
50. What did Allah promise those men who wear women clothes and women who wear the male clothing according to Hadith?
    A. Reward
    B. Punishment
    C. Curse
    D. Confusion.

Contact 0724333200/0795491185 for marking schemes or order online at www.kenyaeducators.co.ke